Cours de jeu d'échecs
Exercices

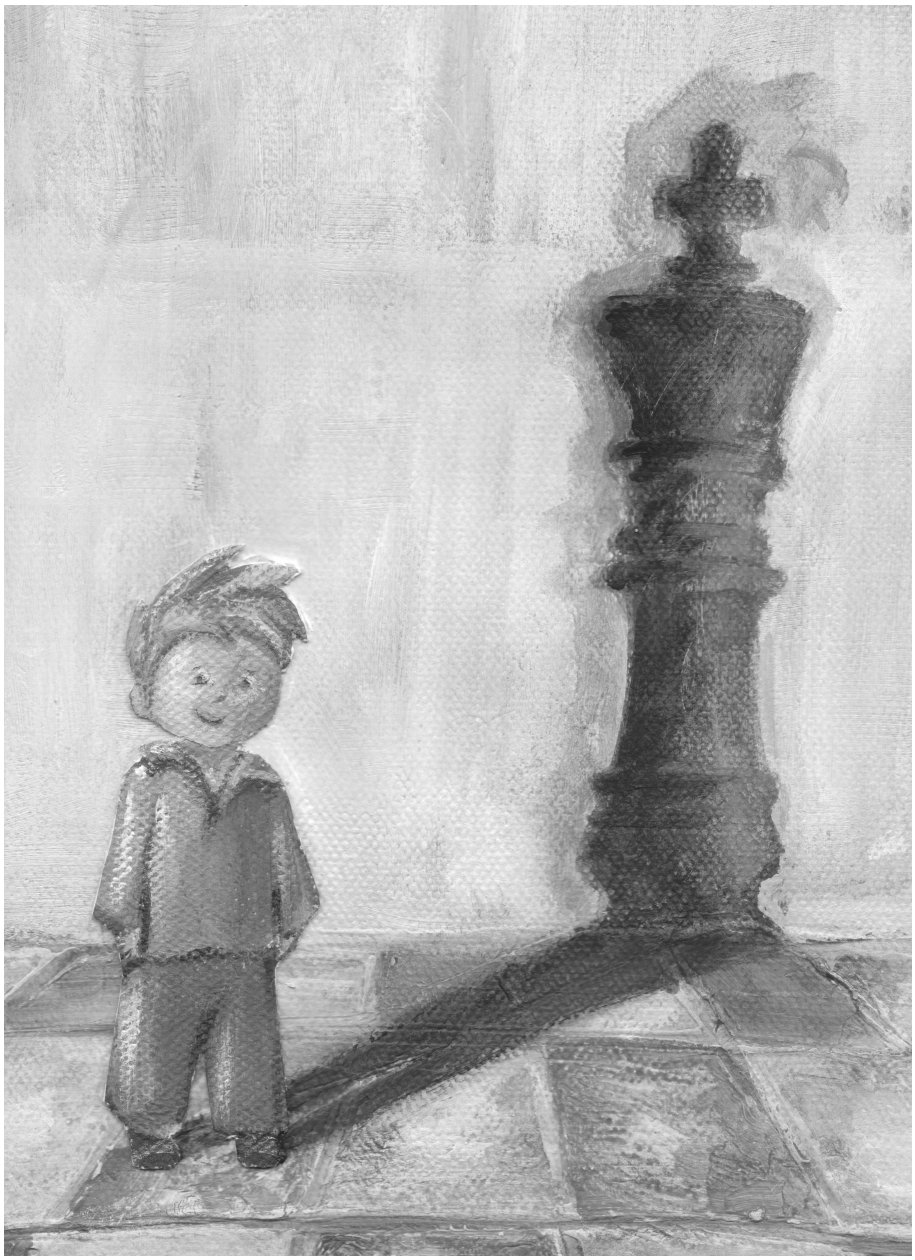

BIELIK Frédéric

F.E.F.B. Fédération Échiquéenne Francophone de Belgique – 2015

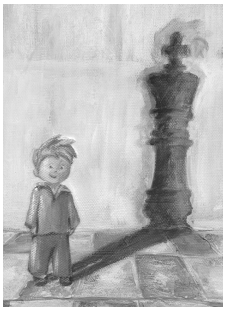

Remerciements.

Ce document a été réalisé sous l'impulsion de Hainaut Culture Tourisme (secteur éducation permanente), de la commune d'Estinnes, de la Fédération Échiquéenne Francophone de Belgique et de a1-h8 asbl ; avec le soutien du Plan de Cohésion Sociale
Je remercie tout particulièrement Aurore Gillet, Frédéric Belva et Raymond Van Melsen pour leurs conseils avisés.

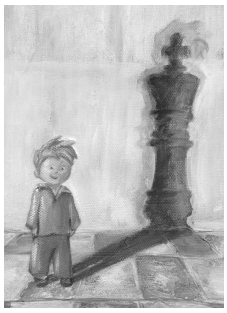

Nom : 7

Prénom :

Classe :

Date :

L'échiquier

/10

1. Lequel de ces diagrammes représente un échiquier ? **/2**

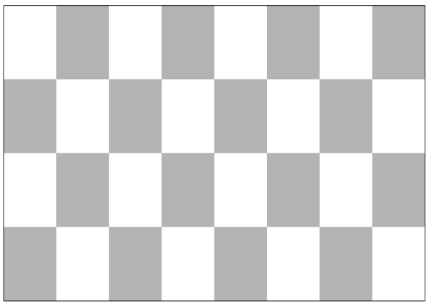

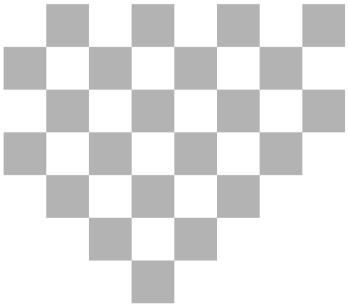

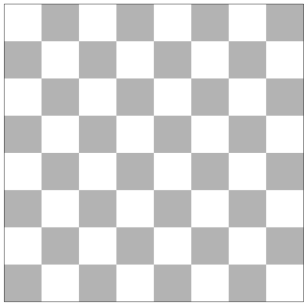

❑ ❑ ❑

2. Lequel de ces échiquiers est bien positionné ? **/2**

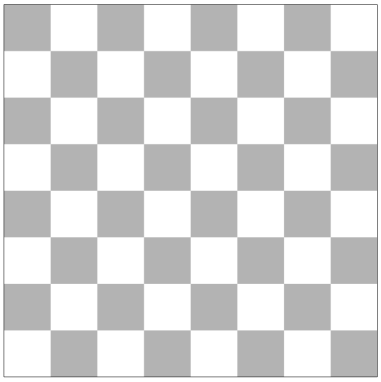

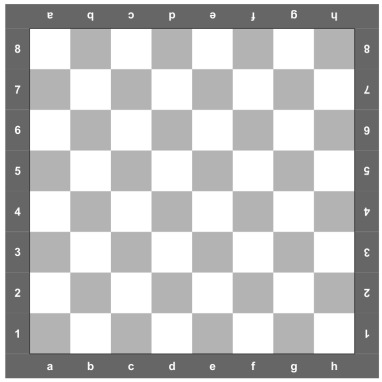

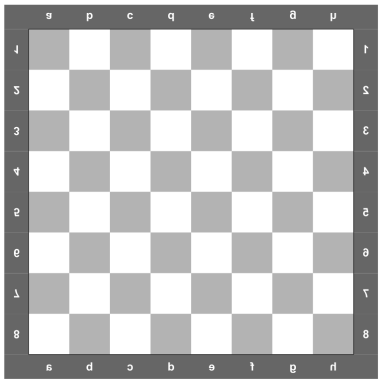

❑ ❑ ❑

3. Diagramme 1 – Colorie en jaune les colonnes b et g et en rouge, les cases d4 et h3. **/2**
Diagramme 2 – Colorie en vert les rangées 2 et 7 et en rouge les cases b6 et f3. **/2**
Diagramme 3 – Colorie en bleu la diagonale a1-h8 et en rouge les cases b7 et g2. **/2**

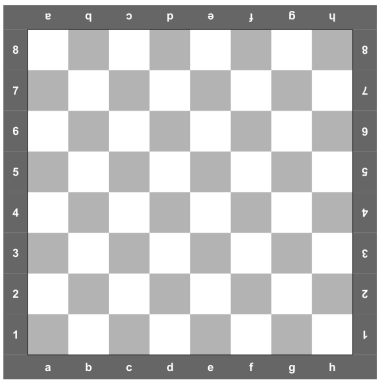

1

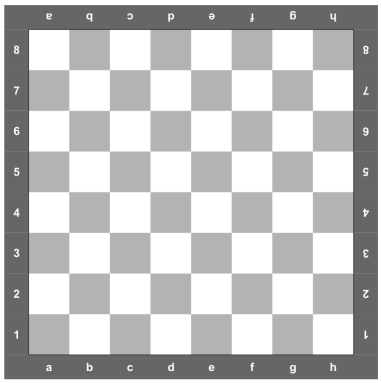

2

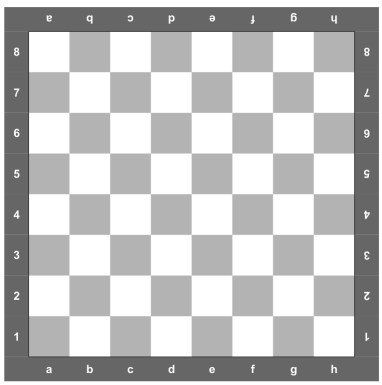

3

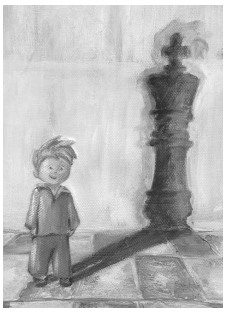

Nom : 8

Prénom :

Classe :

Date :

L'échiquier, suite

/10

1. Diagramme 1 – Colorie en jaune l'aile Dame. **/2**
Diagramme 2 – Colorie en vert le camp des Noirs **/2**
Diagramme 3 – Colorie en bleu le centre **/2**

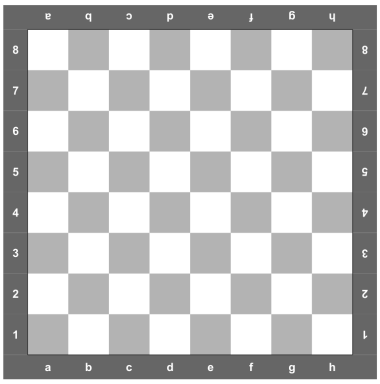

1

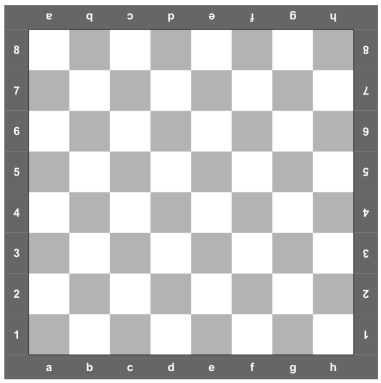

2

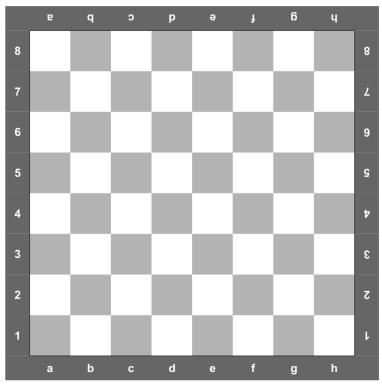

3

2.

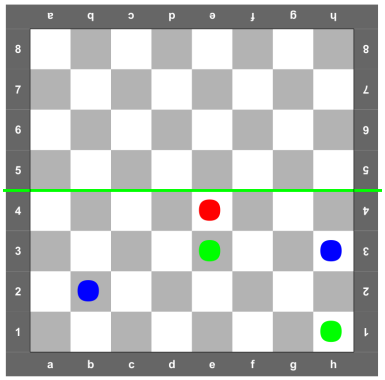

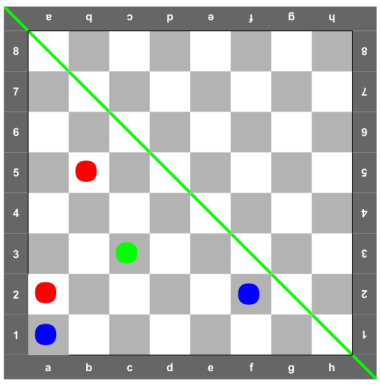

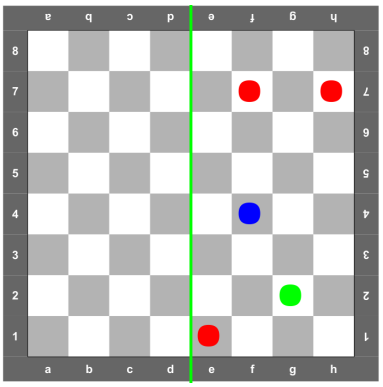

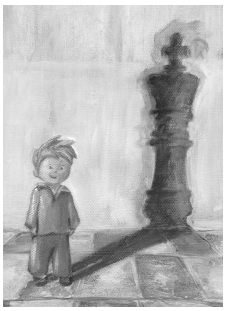

Effet miroir. **/4**
Des pastilles de couleurs se trouvent sur l'échiquier, face à un miroir représenté par la ligne verte. Représente le reflet de ces pastilles sur l'autre moitié de l'échiquier.

Nom : 10

Prénom :

Classe :

Date :

Le Roi - R

/20

1.

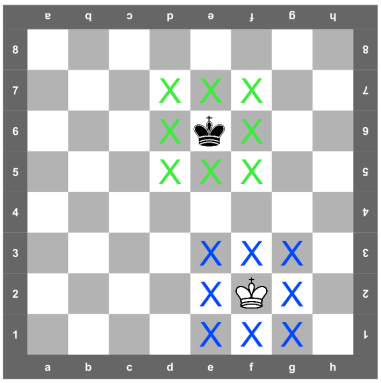

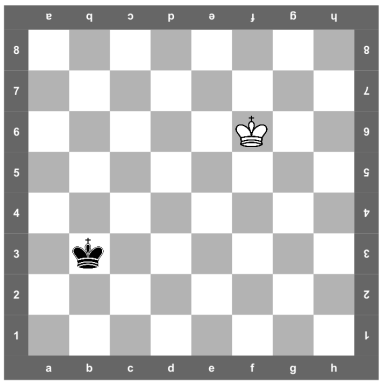

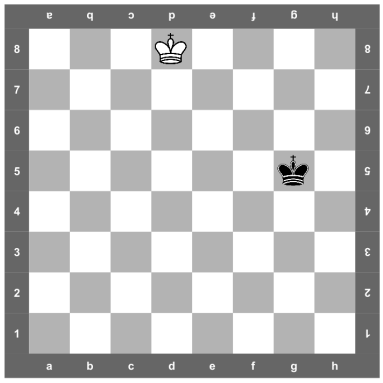

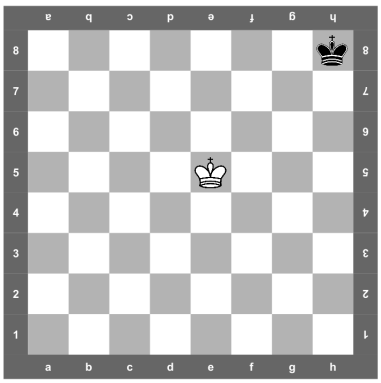

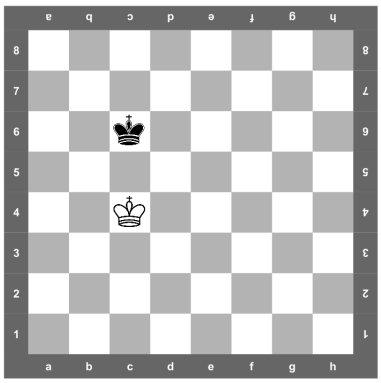

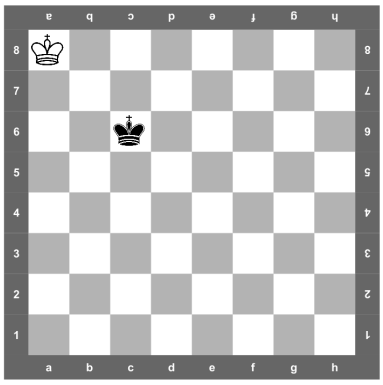

Coche en bleu les cases accessibles au Roi Blanc. /10
Coche en vert les cases accessibles au Roi Noir.

2.

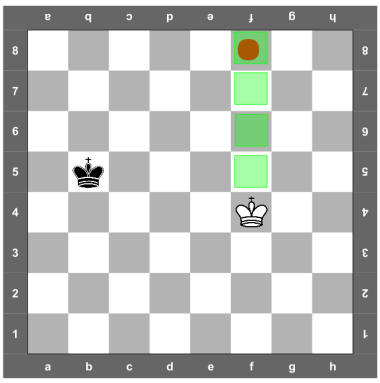

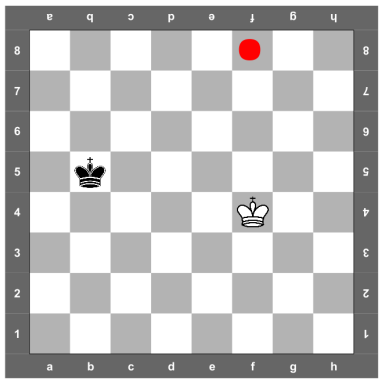

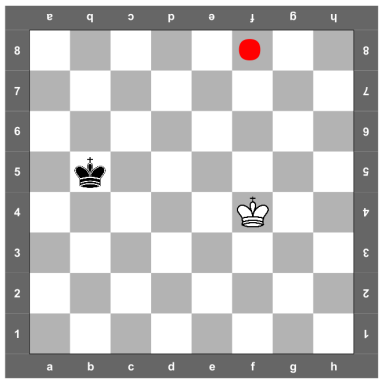

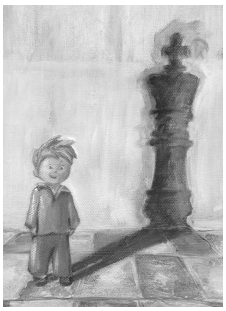

Le Roi Blanc doit se rendre le plus vite possible sur la case f8 . /10
La ligne droite semble le chemin le plus court. Il compte 4 cases.
Est-ce le seul ? Non. Propose 2 autres chemins de 4 cases au Roi Blanc pour atteindre f8.

Nom :

Prénom :

Classe :

Date :

11

Le Roi – R, suite

/20

1. Écris la définition du principe d'opposition entre les 2 Rois **/2**

2.

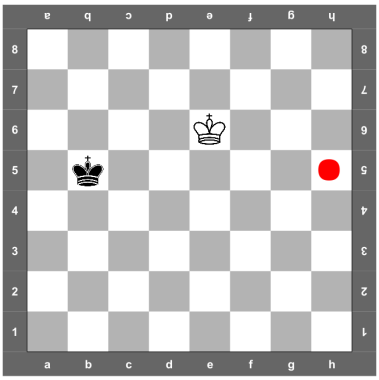

Qui va capturer la pastille ? Les Blancs (B) ou les Noirs (N) ? **/18**

❑ Personne

❑ B

❑ N

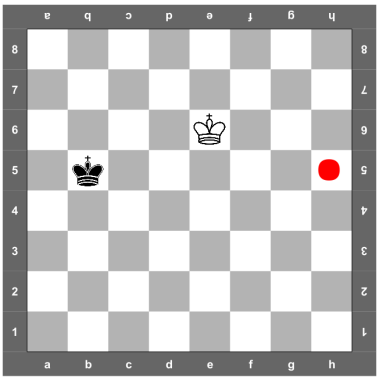

❑ Personne

❑ B

❑ N

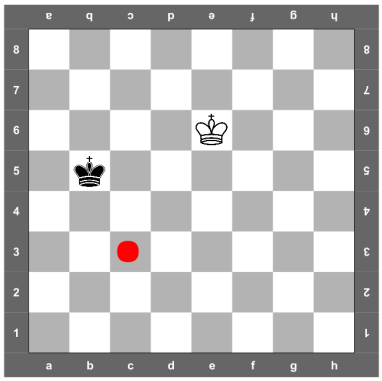

❑ Personne

❑ B

❑ N

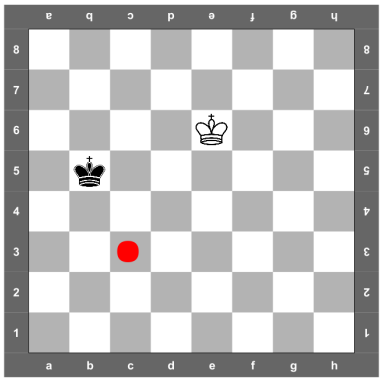

❑ Personne

❑ B

❑ N

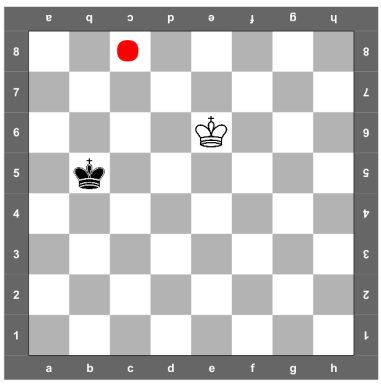

❑ Personne

❑ B

❑ N

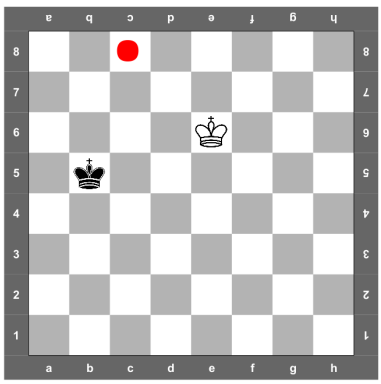

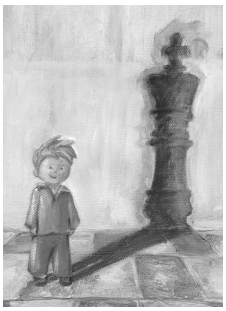

❑ Personne

❑ B

❑ N

Nom : 13

Prénom :

Classe :

Date :

La Tour – T

/20

1.

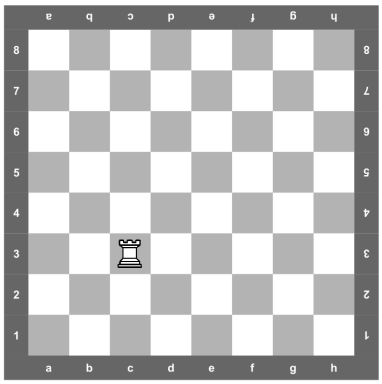

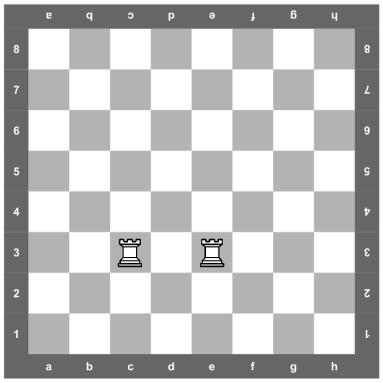

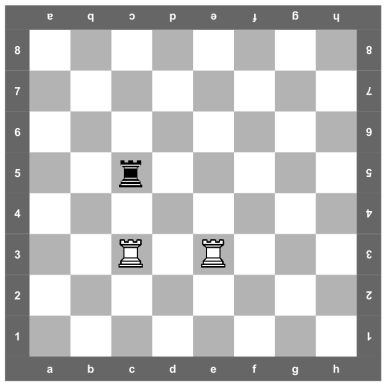

Indique d'une croix toutes les cases que peut atteindre la Tour Blanche située en c3 en 1 coup. /6

2.

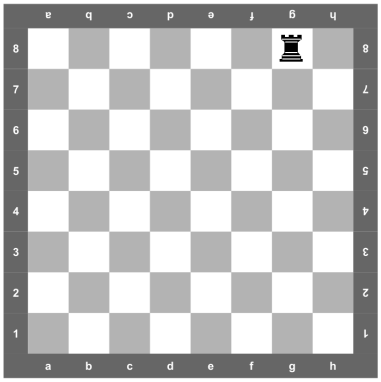

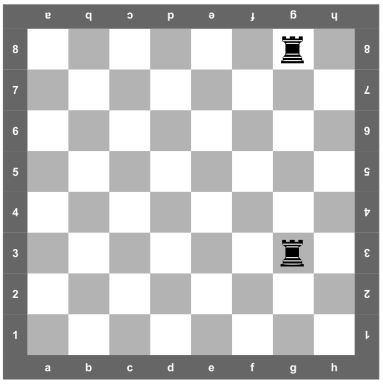

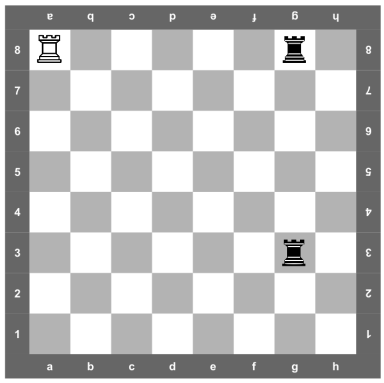

Indique d'une croix toutes les cases que peut atteindre la Tour Noire située en g8, en 1 coup. /6

3.

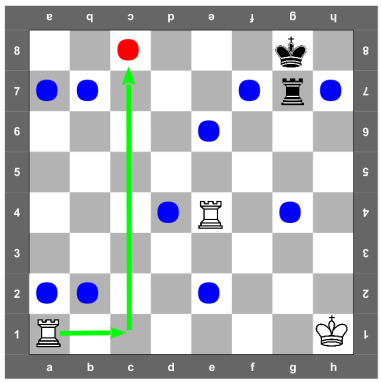

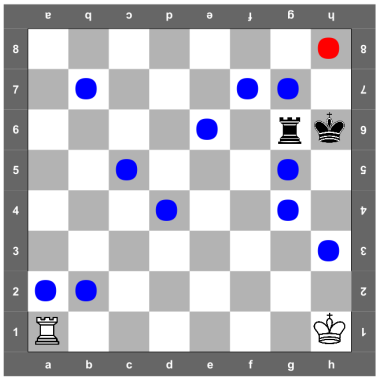

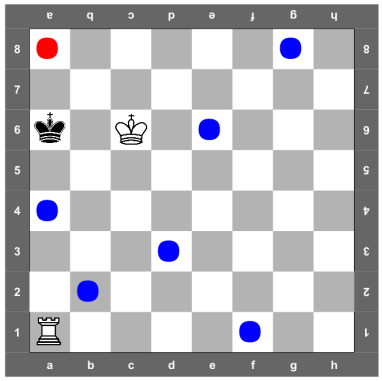

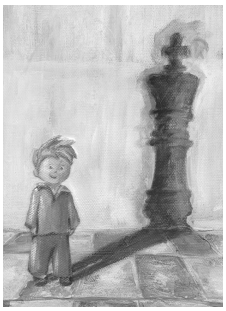

La Tour Blanche qui est sur la case a1 doit se rendre sur la case marquée de la pastille rouge. Trace le plus court chemin. Inspire-toi du modèle. /8

Nom :

Prénom : 14

Classe :

Date :

La Tour – T, suite

/12

1. Voici 3 situations où les Blancs et les Noirs convoitent les pastilles vertes. /6
En 1 seul coup, combien de pastilles peuvent prendre Roi et tour de chaque camp ?
Attention, aucune pièce ne peut se faire prendre !

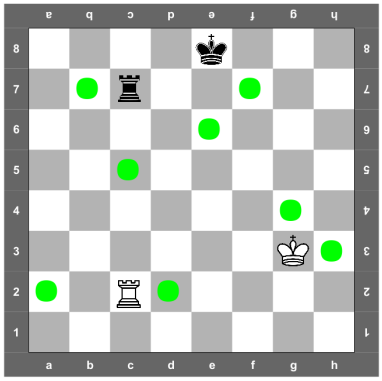

	Blancs	Noirs
R		
T		

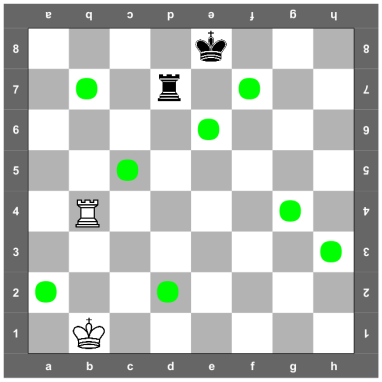

	Blancs	Noirs
R		
T		

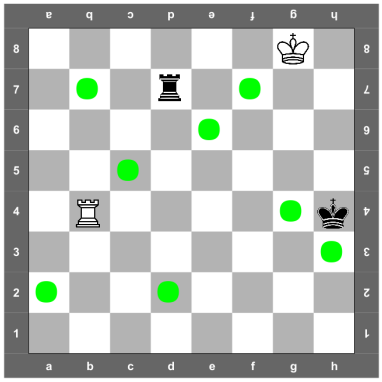

	Blancs	Noirs
R		
T		

2. Voici 3 autres situations où les Blancs et les Noirs convoitent toujours les pastilles vertes. /6
En 1 seul coup, combien de pastilles peut prendre chaque camp ?
Attention, aucune pièce ne peut se faire prendre !

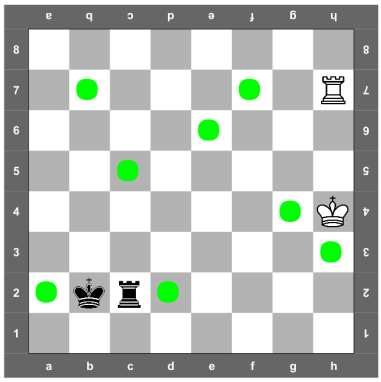

Blancs	Noirs

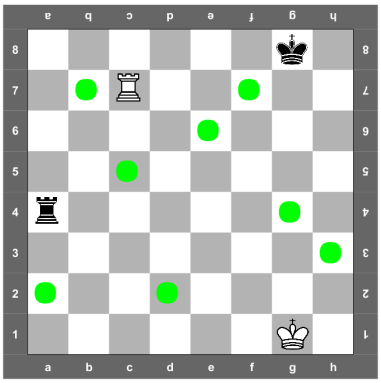

Blancs	Noirs

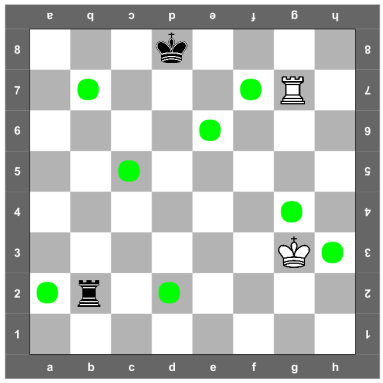

Blancs	Noirs

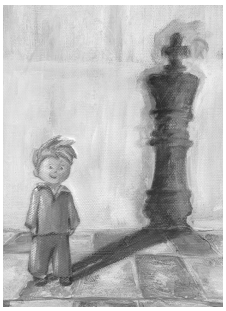

Nom : 15

Prénom :

Classe :

Date :

La Tour – T, suite

/18

1.

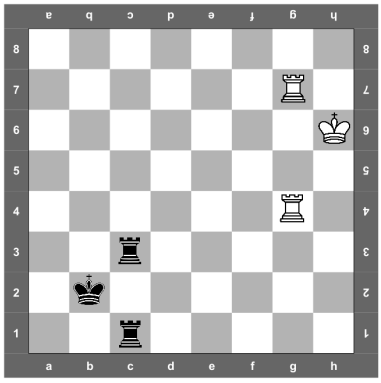

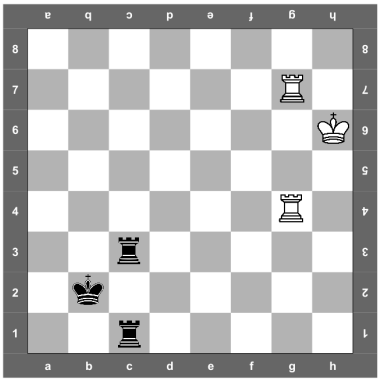

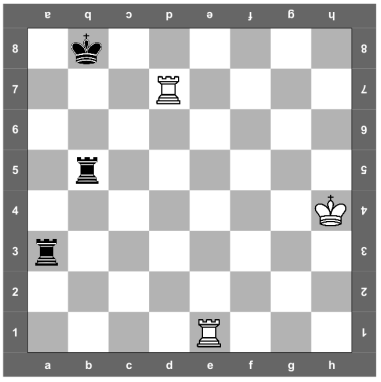

Attaque du Roi. /6

Trace à l'aide d'une flèche un coup pour attaquer le Roi.

2.

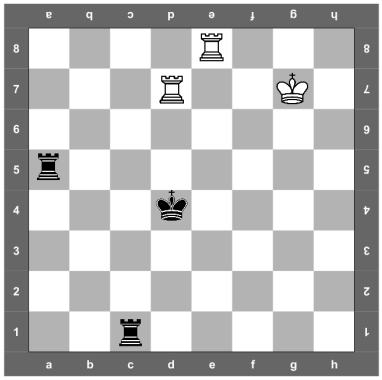

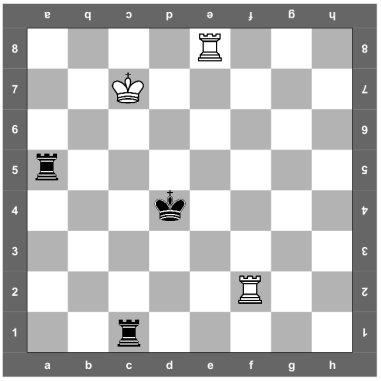

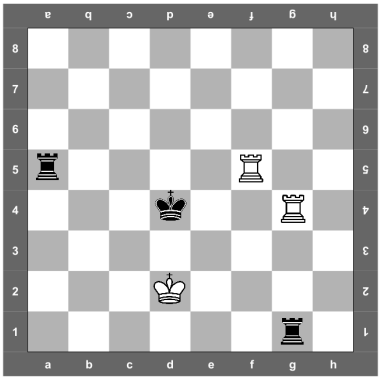

Défense du Roi. /6

Trace à l'aide d'une flèche un coup pour défendre la Roi.

3.

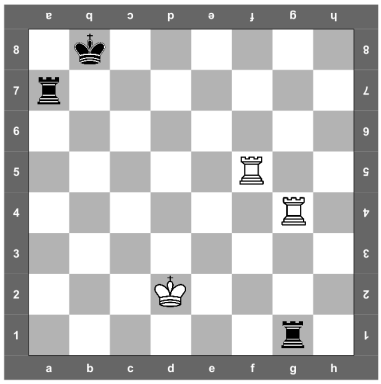

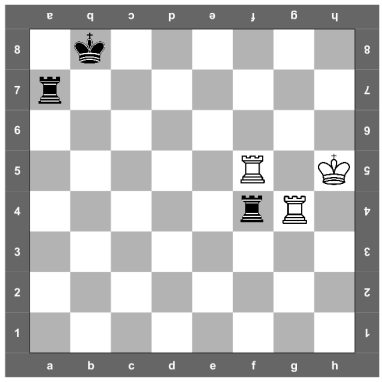

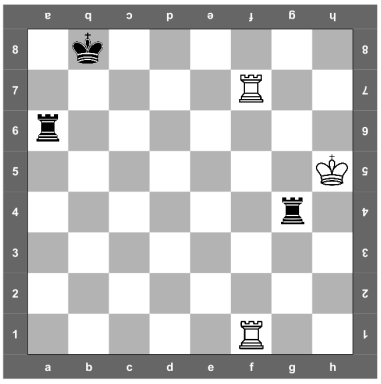

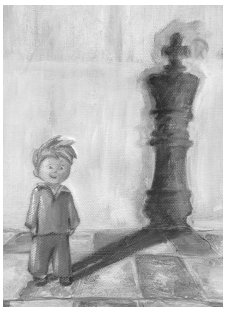

Prise de pièce. /6

Trace à l'aide d'une flèche le meilleur coup pour prendre une pièce.

Nom : 18

Prénom :

Classe :

Date :

 # - Échec et mat 1

/9

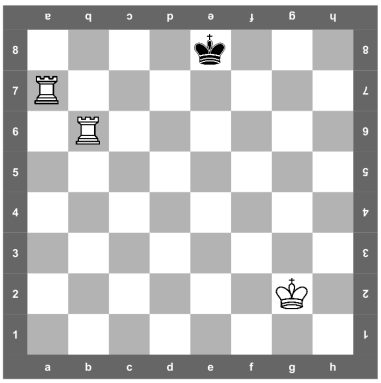

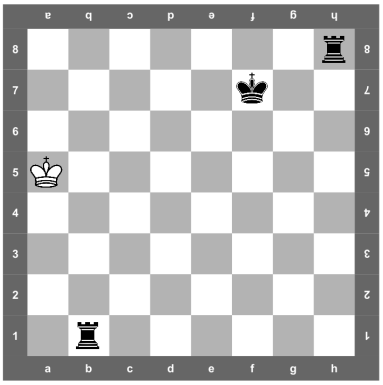

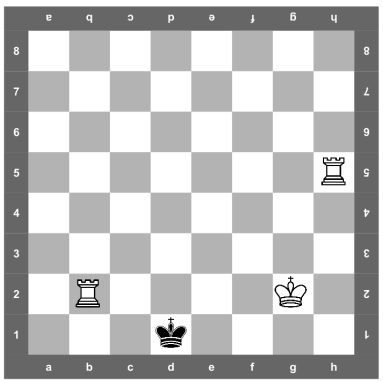

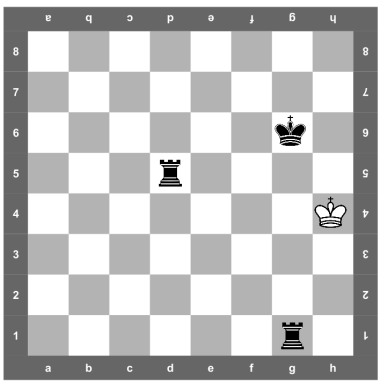

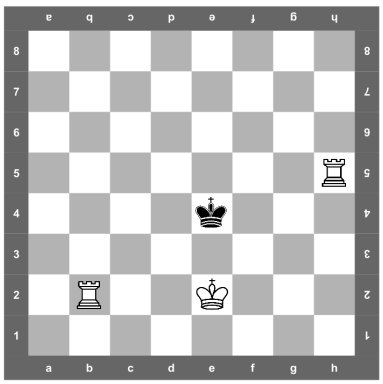

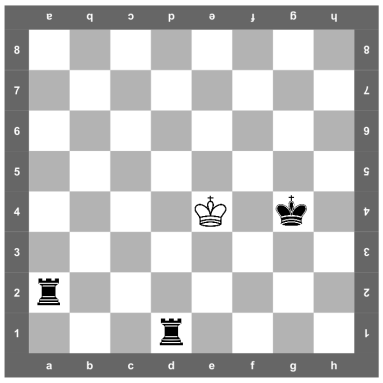

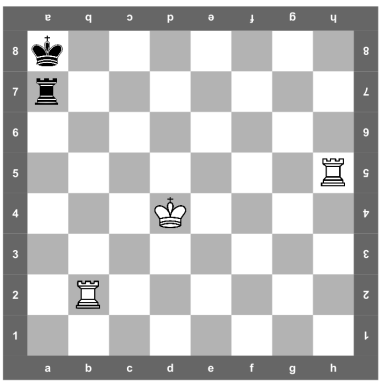

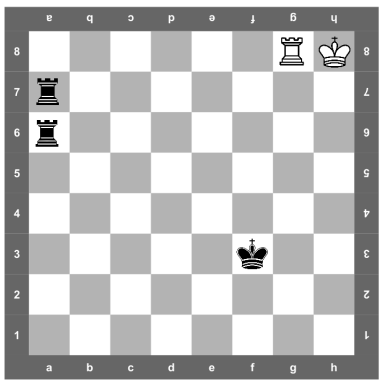

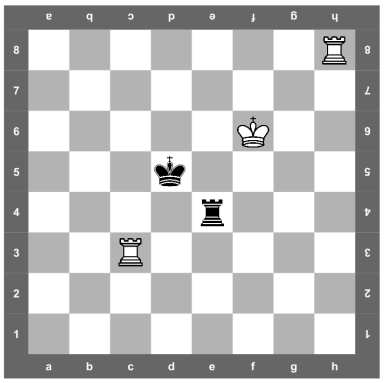

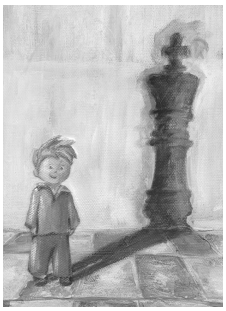

Mats en 1 coup
Trace à l'aide d'une flèche le mouvement de la Tour qui mate le Roi adverse.

Nom : 19

Prénom :

Classe :

Date :

 # - Échec et mat 2

/9

Mats en 1 coup

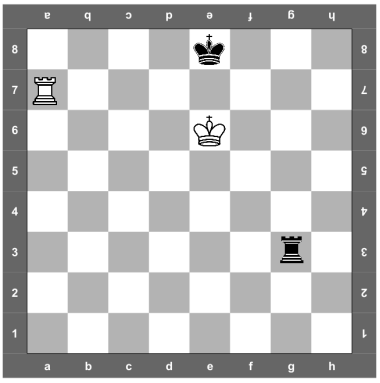

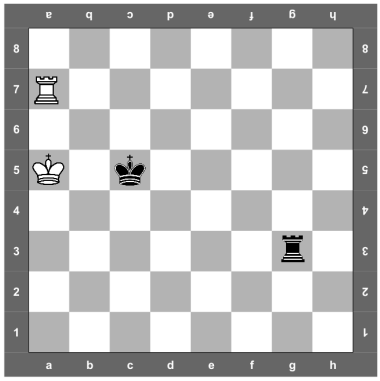

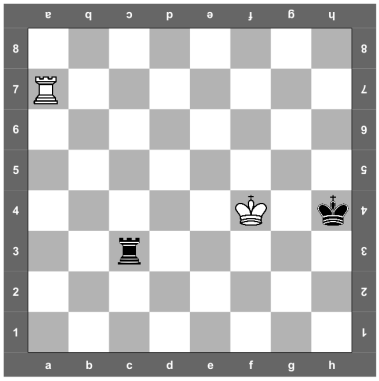

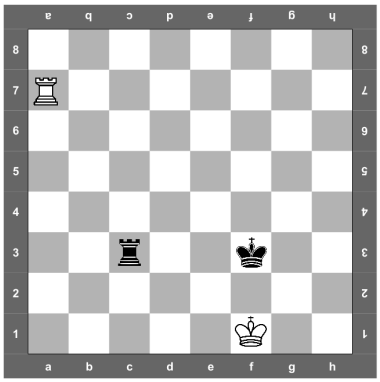

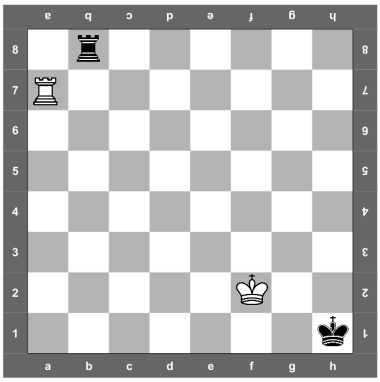

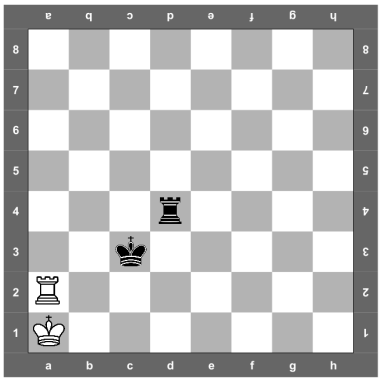

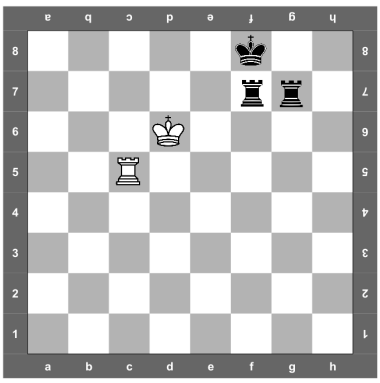

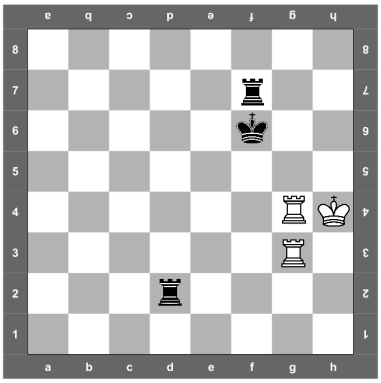

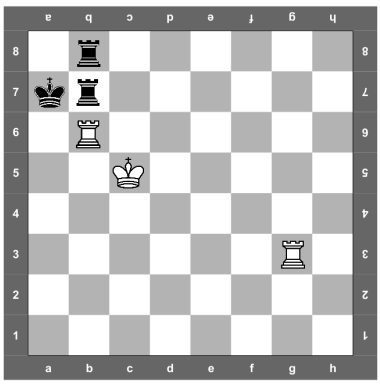

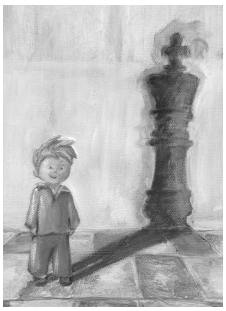

Trace à l'aide d'une flèche le mouvement de la Tour qui mate le Roi adverse.

Nom : 21

Prénom :

Classe :

Date :

Le Fou - F

/20

1.

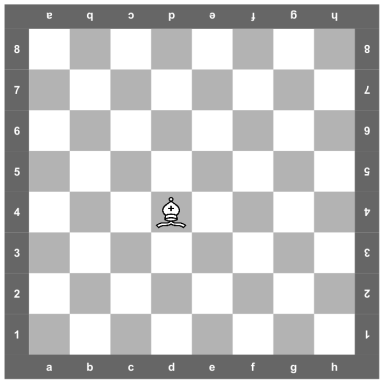

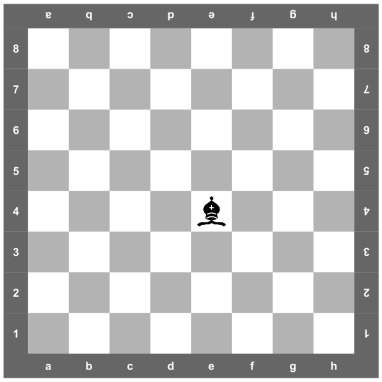

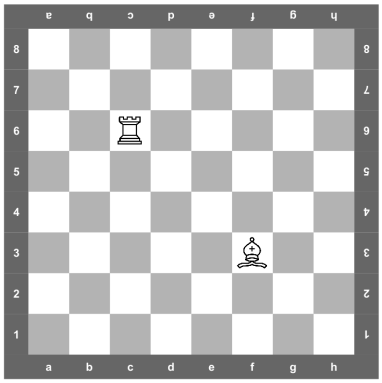

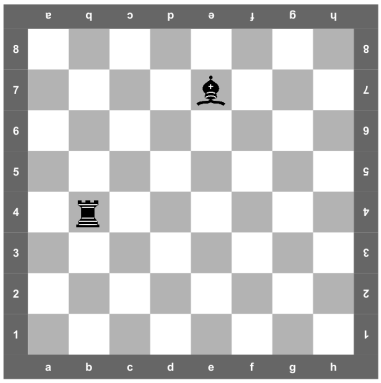

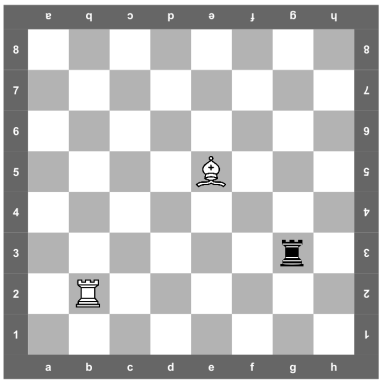

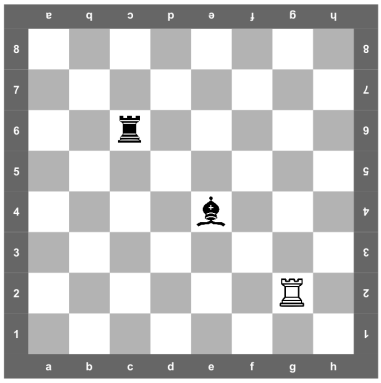

Indique d'une croix les différentes cases que le Fou peut atteindre en 1 coup. **/12**

3.

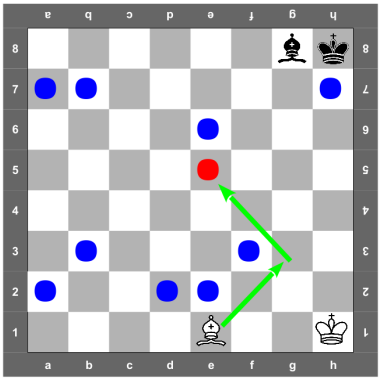

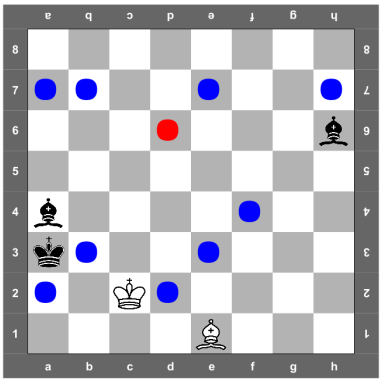

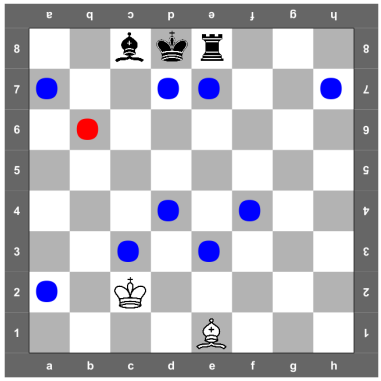

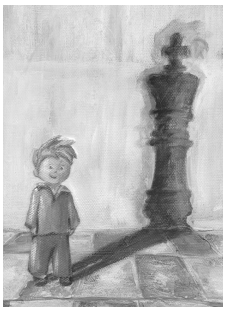

Le Fou Blanc qui est sur la case e1 doit se rendre sur la case marquée de la pastille rouge.
Trace le plus court chemin. Inspire-toi du modèle. **/8**

Nom : 22

Prénom :

Classe :

Date :

Le Fou – F, suite

/12

1. Voici 3 situations où les Blancs et les Noirs convoitent les pastilles vertes. /6
En 1 seul coup, combien de pastilles peuvent prendre Roi, Tour et Fou de chaque camp ?
Attention, aucune pièce ne peut se faire prendre !

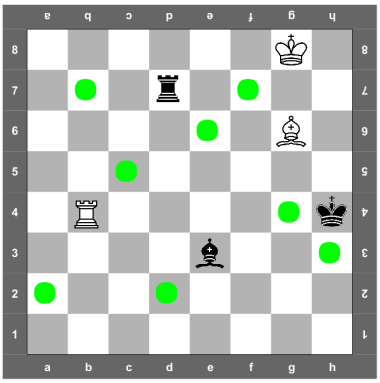

	Blancs	Noirs
R		
T		
F		

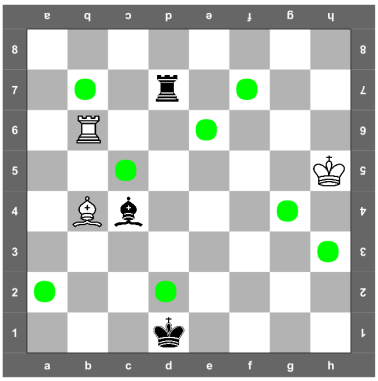

	Blancs	Noirs
R		
T		
F		

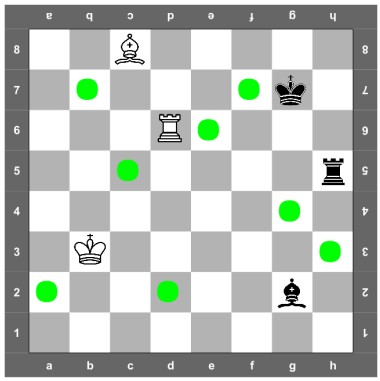

	Blancs	Noirs
R		
T		
F		

2. Voici 3 autres situations où les Blancs et les Noirs convoitent toujours les pastilles vertes. /6
En 1 seul coup, combien de pastilles peut prendre chaque camp ?
Attention, aucune pièce ne peut se faire prendre !

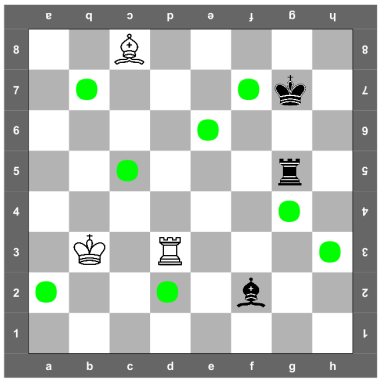

Blancs	Noirs

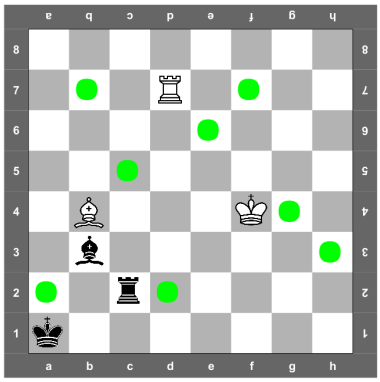

Blancs	Noirs

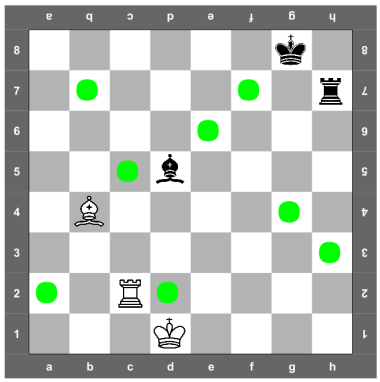

Blancs	Noirs

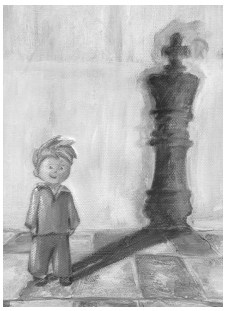

Nom : 23

Prénom :

Classe :

Date :

- Échec et mat 3

/9

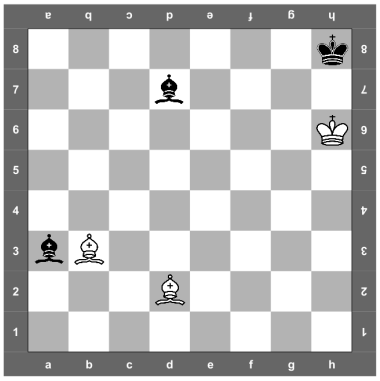

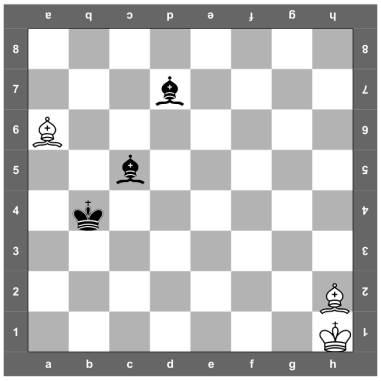

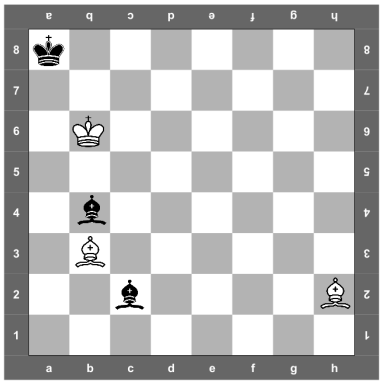

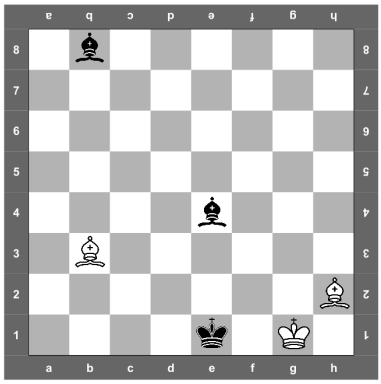

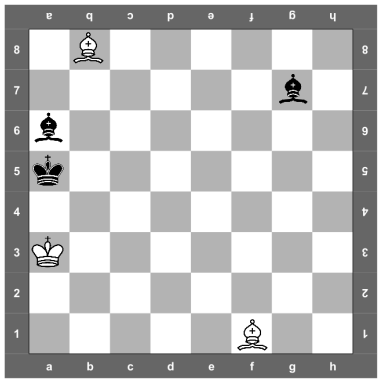

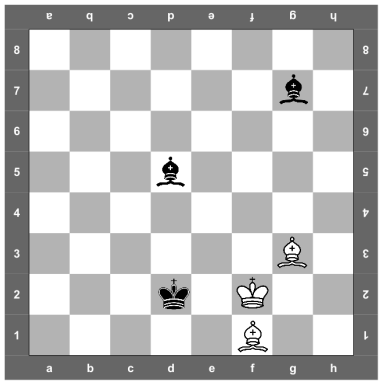

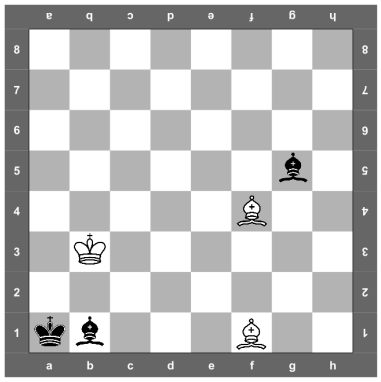

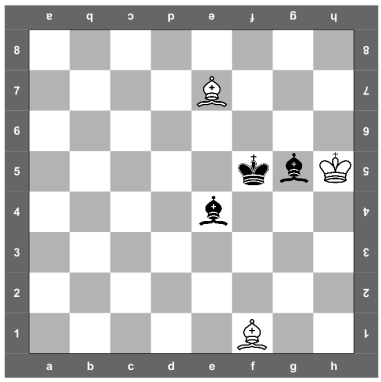

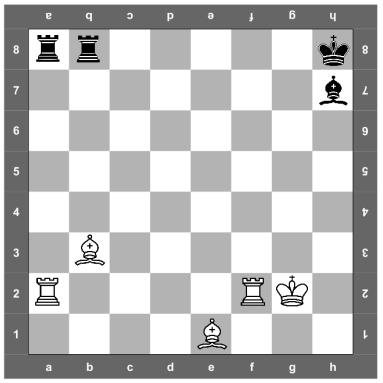

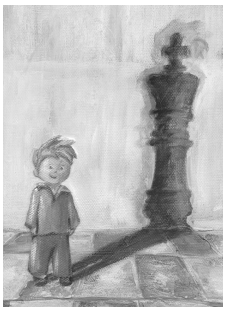

Mats en 1 coup
Trace à l'aide d'une flèche le mouvement du Fou qui mate le Roi adverse.

Nom : 24

Prénom :

Classe :

Date :

 # - Échec et mat 4

/9

Mats en 1 coup

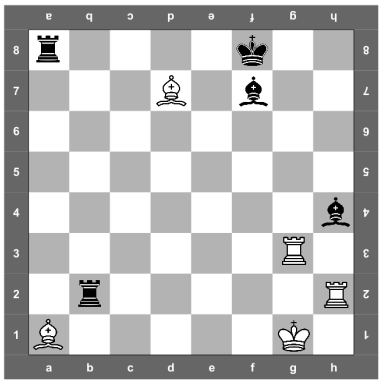

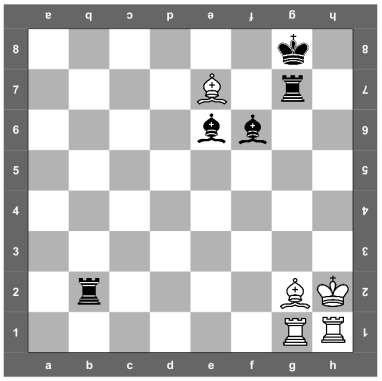

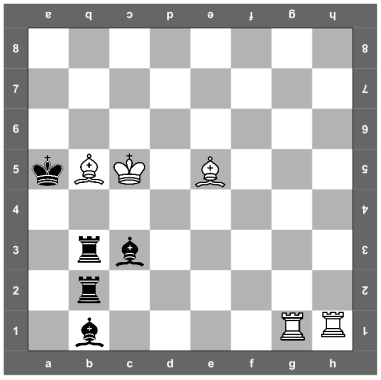

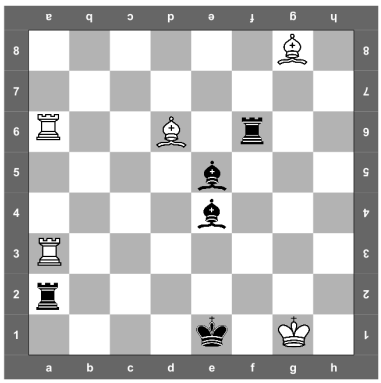

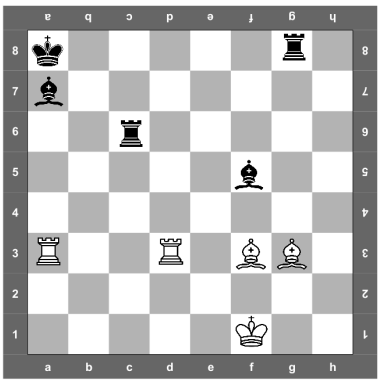

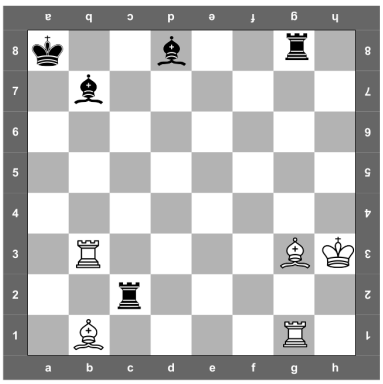

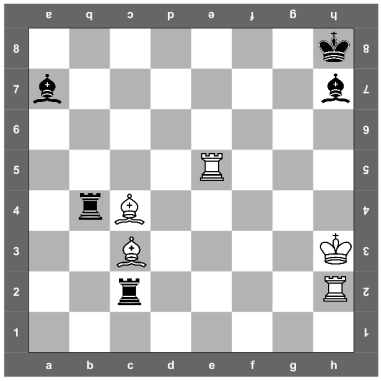

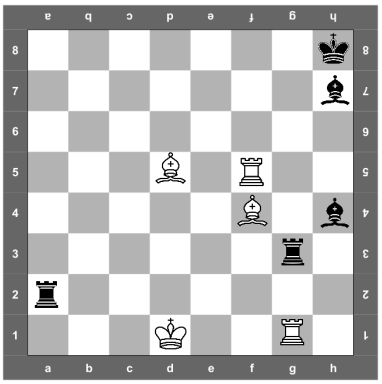

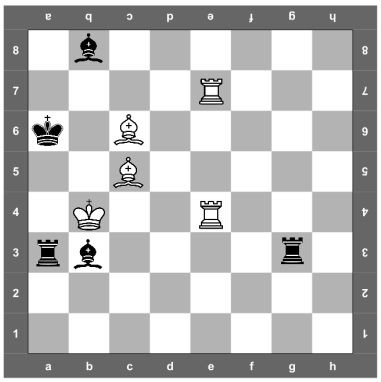

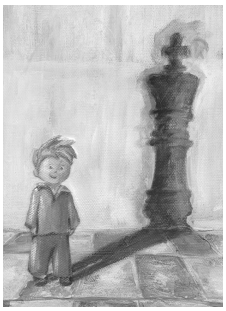

Trace à l'aide d'une flèche le mouvement de la pièce qui mate le Roi adverse.

Nom : 26

Prénom :

Classe :

Date :

La Dame - D

/20

1.

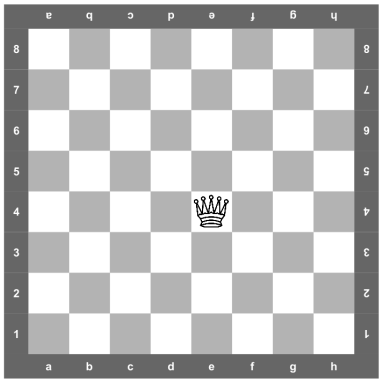

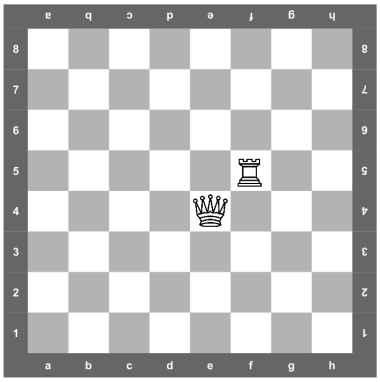

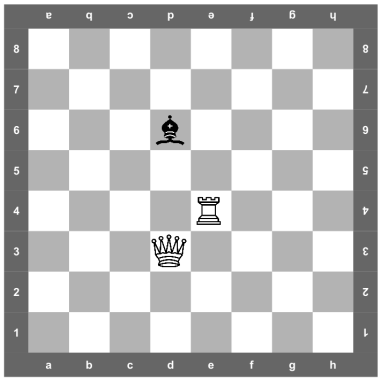

Indique d'une croix toutes les cases que peut atteindre la Dame Blanche en 1 coup. **/6**

2.

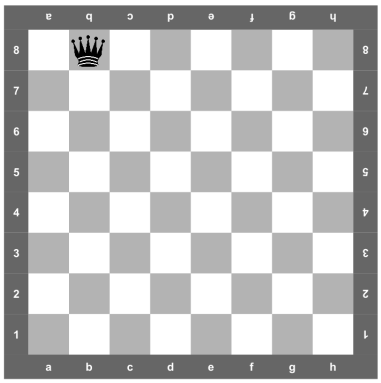

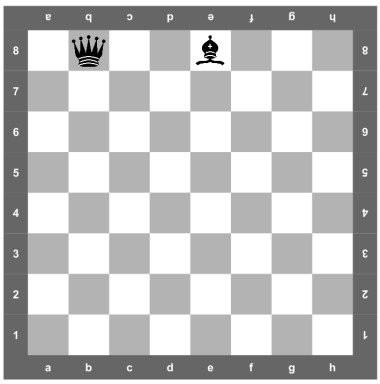

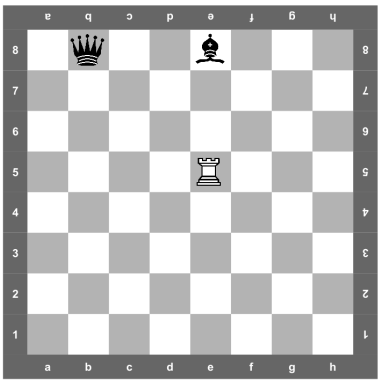

Indique d'une croix toutes les cases que peut atteindre la Dame Noire en 1 coup. **/6**

3.

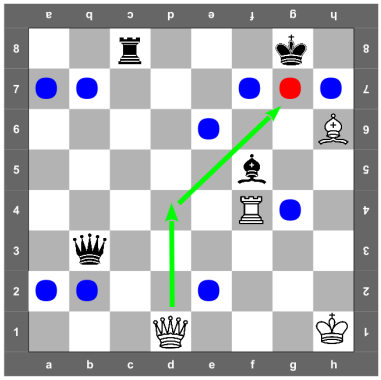

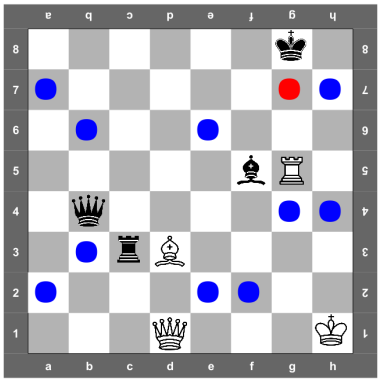

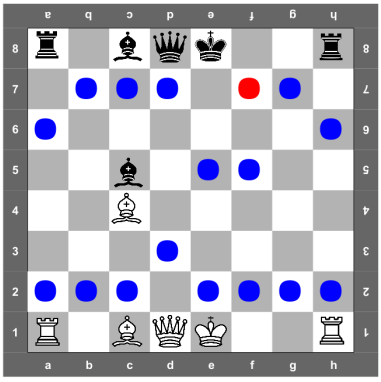

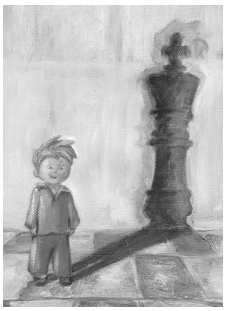

La Dame Blanche qui est sur la case d1 doit se rendre sur la case marquée de la pastille rouge. Trace le plus court chemin. Inspire-toi du modèle. **/8**

Nom : 27

Prénom :

Classe :

Date :

La Dame – D, suite

/12

1. Voici 3 situations où les Blancs et les Noirs convoitent les pastilles vertes. /6
En 1 seul coup, combien de pastilles peuvent prendre Roi, Tour, Fou et Dame de chaque camp ?
Attention, aucune pièce ne peut se faire prendre !

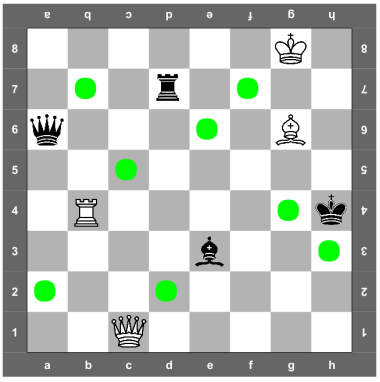

	Blancs	Noirs
R		
T		
F		
D		

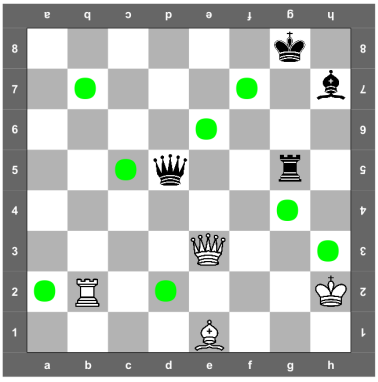

	Blancs	Noirs
R		
T		
F		
D		

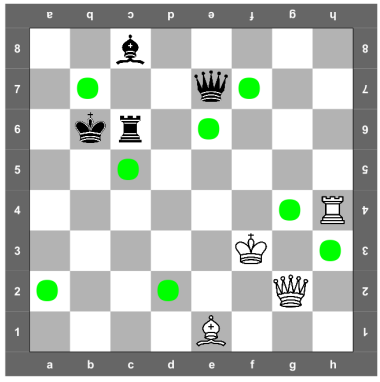

	Blancs	Noirs
R		
T		
F		
D		

2. Voici 3 autres situations où les Blancs et les Noirs convoitent toujours les pastilles vertes. /6
En 1 seul coup, combien de pastilles peut prendre chaque camp ?
Attention, aucune pièce ne peut se faire prendre !

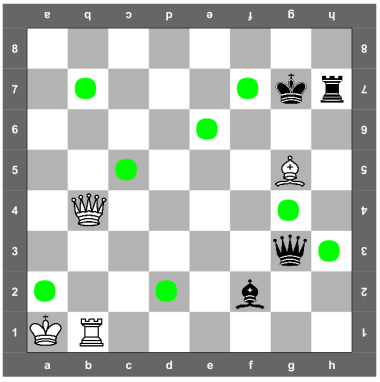

Blancs	Noirs

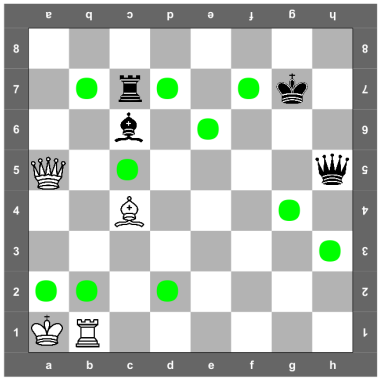

Blancs	Noirs

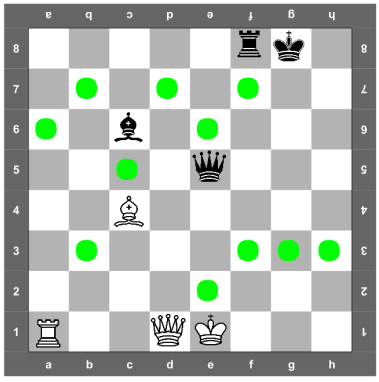

Blancs	Noirs

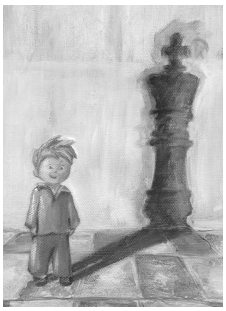

Nom : 29

Prénom :

Classe :

Date :

 # - Échec et mat 5

/9

Mats en 1 coup
Trace à l'aide d'une flèche le mouvement de la Dame qui mate le Roi adverse.

… le baiser de la mort !

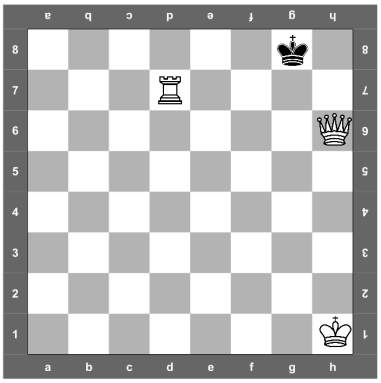

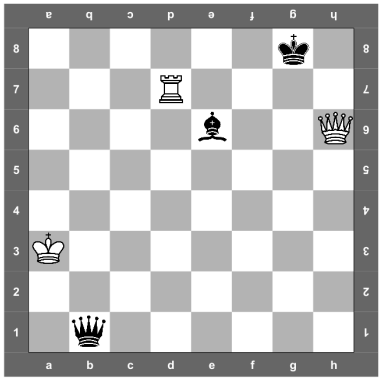

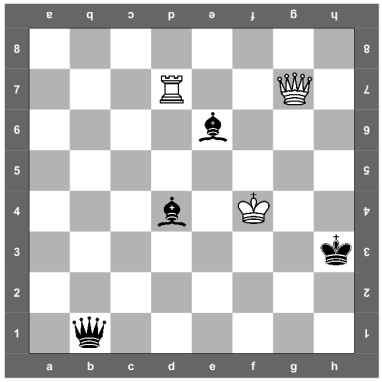

… comme la Tour !

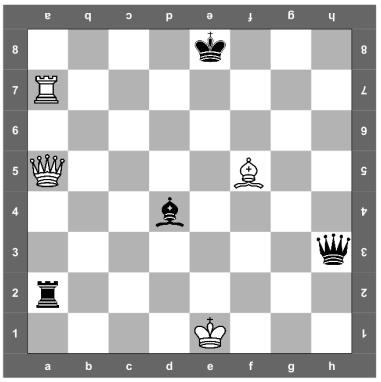

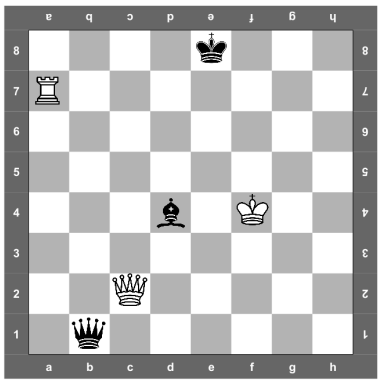

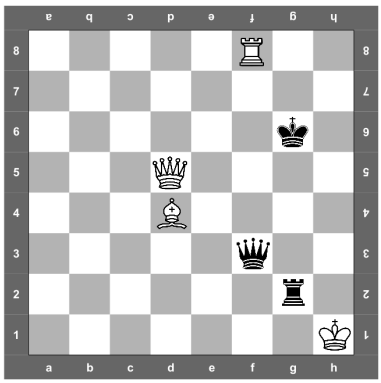

… comme le Fou !

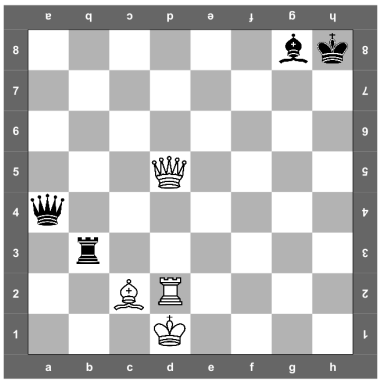

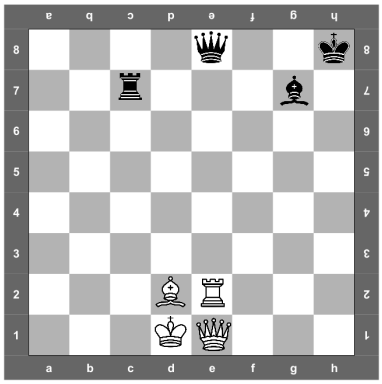

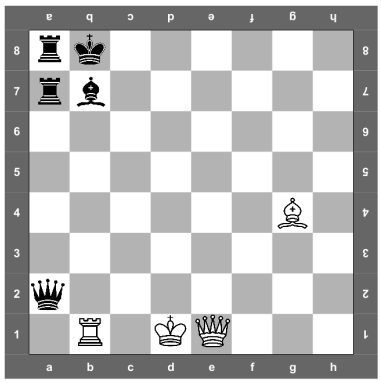

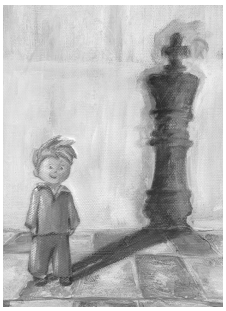

Nom : 30

Prénom :

Classe :

Date :

 # - Échec et mat 6

/9

Mats en 1 coup

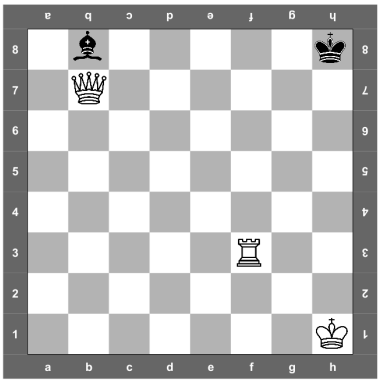

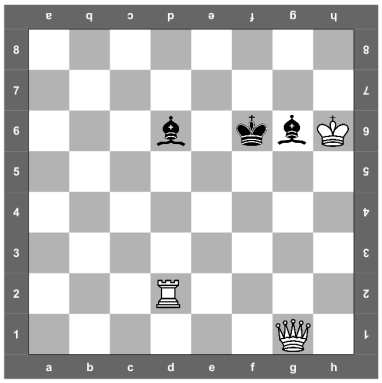

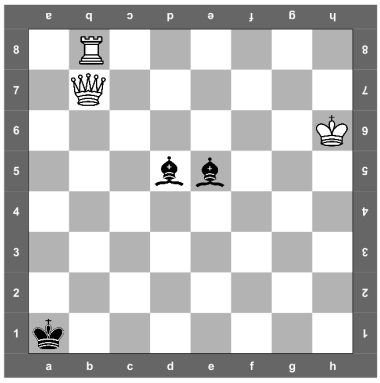

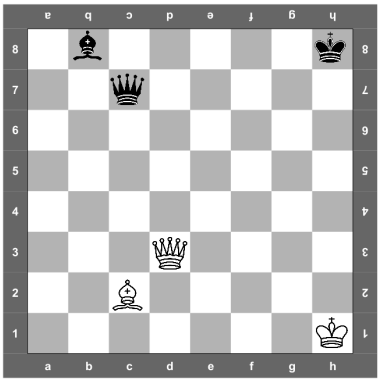

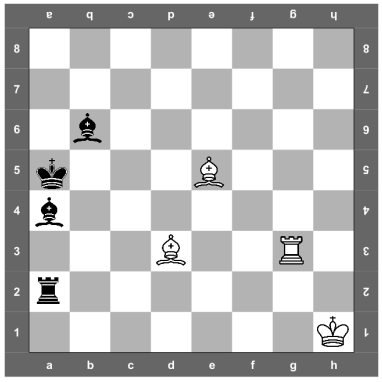

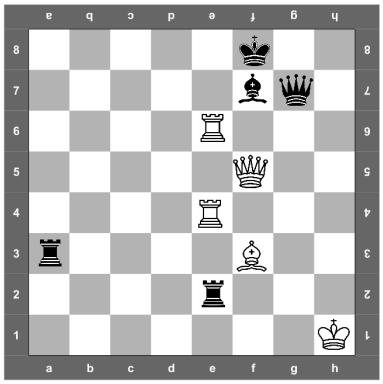

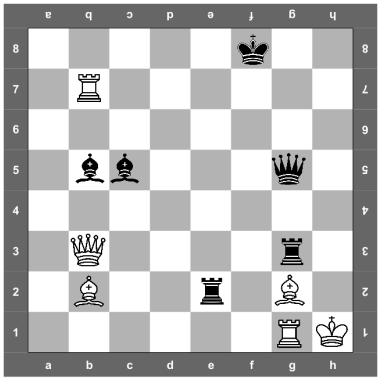

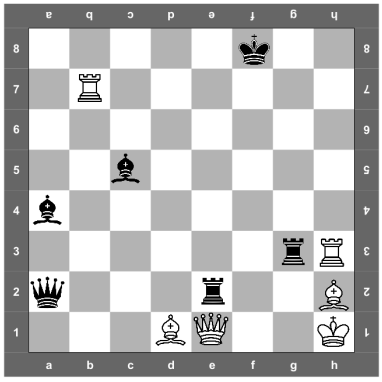

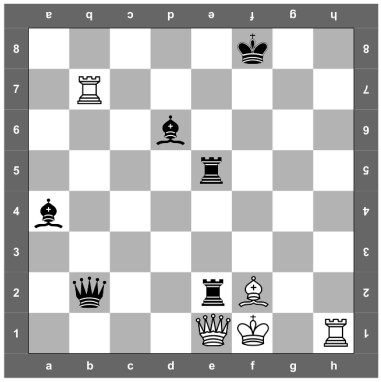

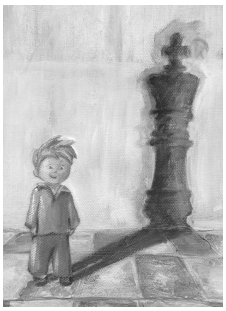

Trace à l'aide d'une flèche le mouvement de la pièce qui mate le Roi adverse.

Nom : 32

Prénom :

Classe :

Date :

Le Cavalier - C

/20

1.

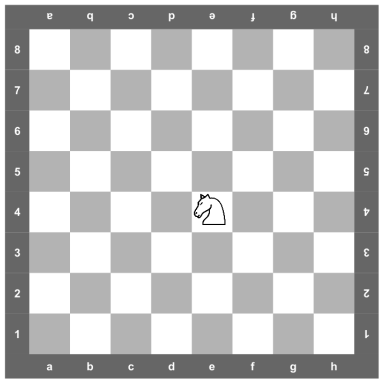

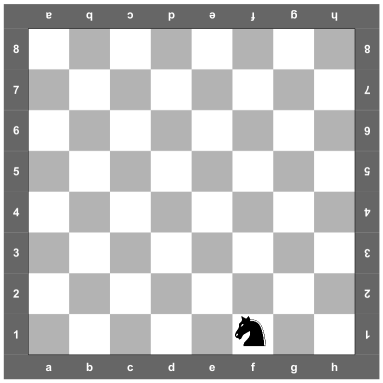

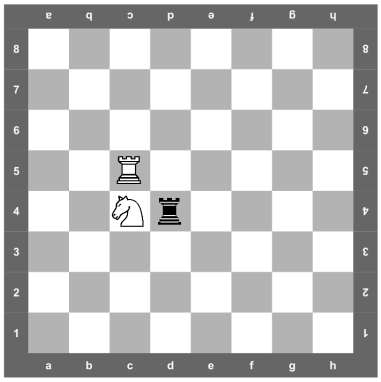

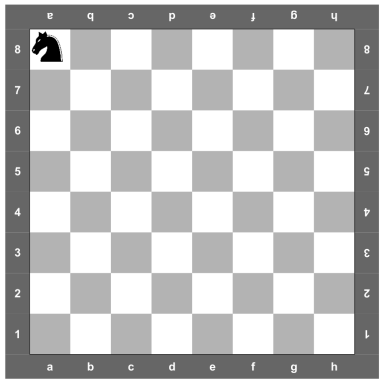

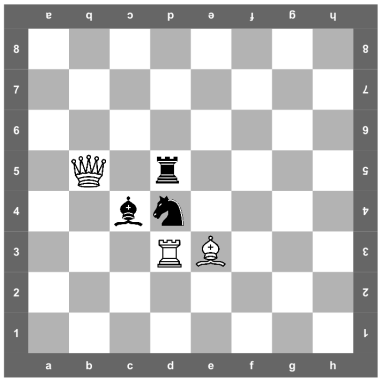

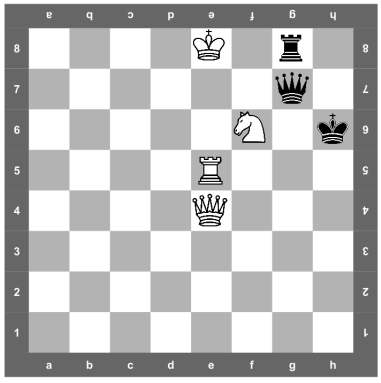

Indique d'une croix toutes les cases que peut atteindre le Cavalier. **/12**

2.

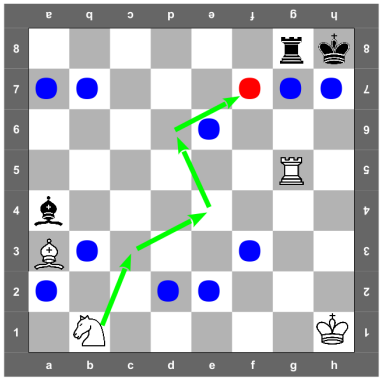

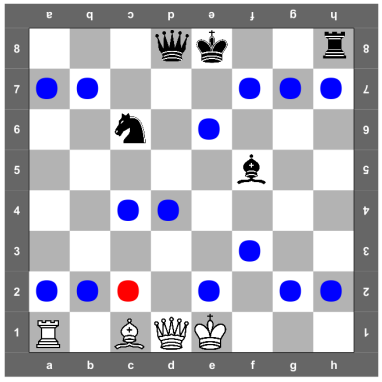

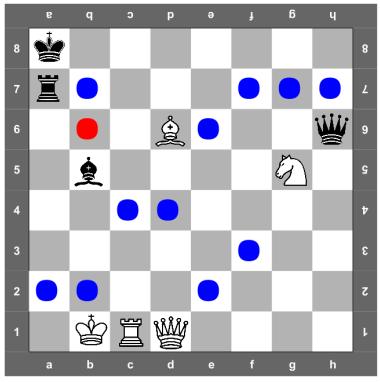

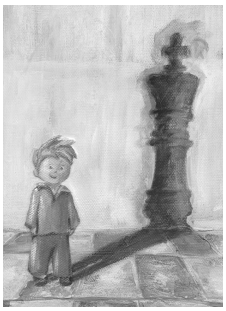

Le Cavalier doit se rendre sur la case marquée de la pastille rouge.
Trace le plus court chemin. Inspire-toi du modèle. **/8**

Nom : 33

Prénom :

Classe :

Date :

 # - Échec et mat 7

/9

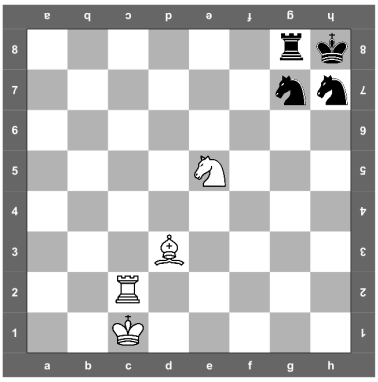

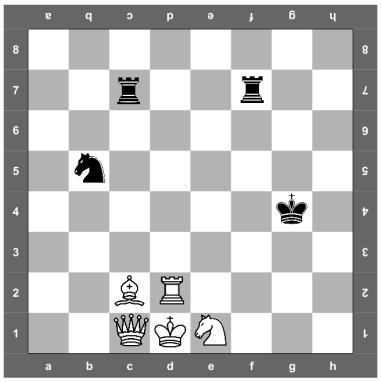

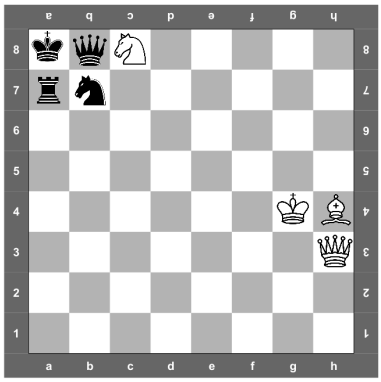

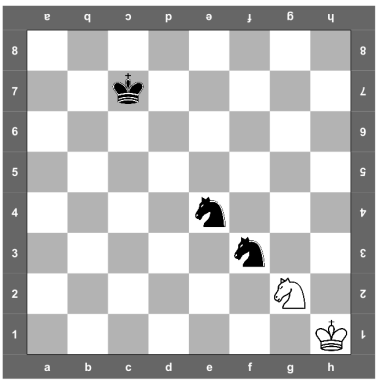

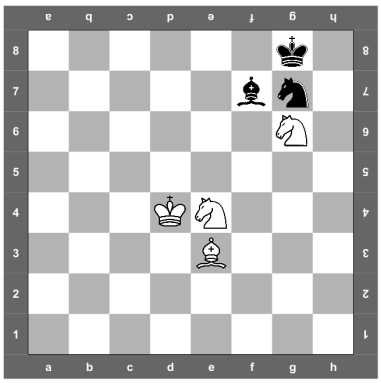

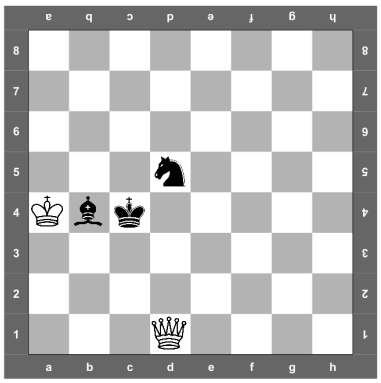

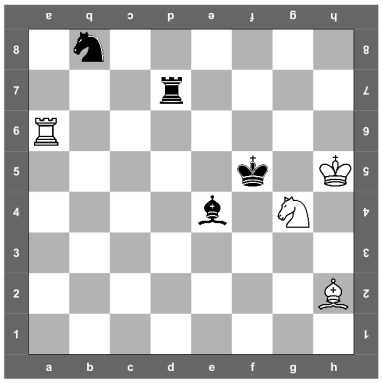

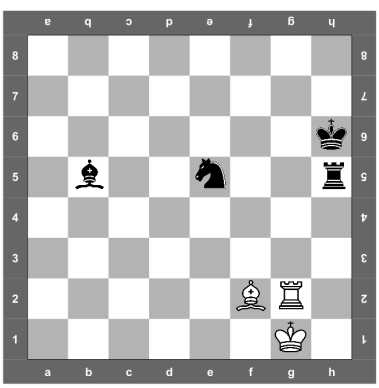

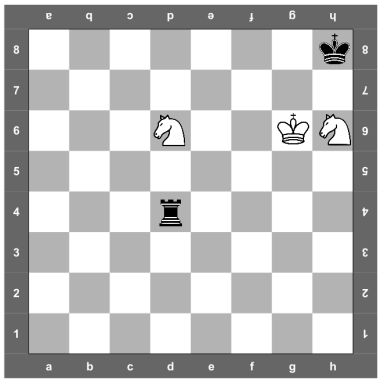

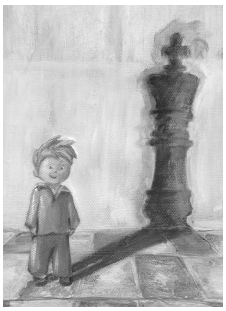

Mats en 1 coup
Trace à l'aide d'une flèche le mouvement du Cavalier qui mate le Roi adverse.

Nom :

Prénom : 36

Classe :

Date :

Le pion

/21

1.

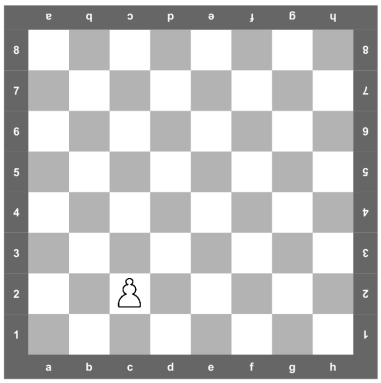

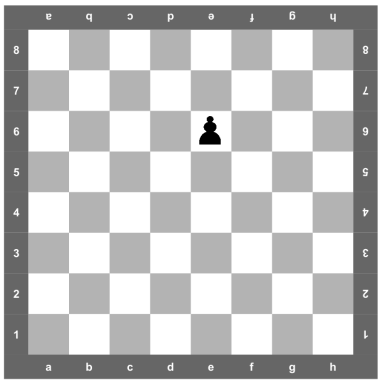

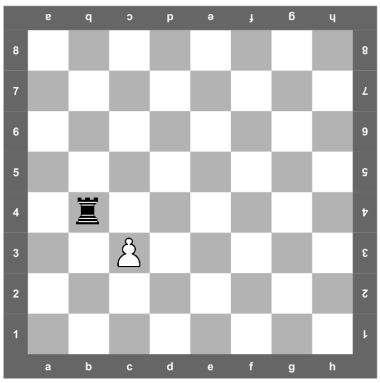

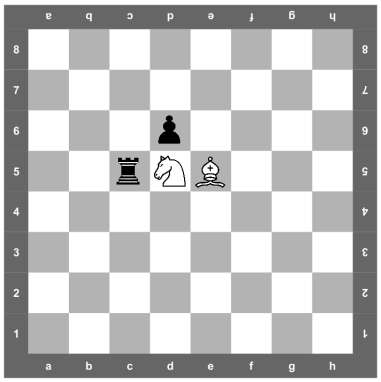

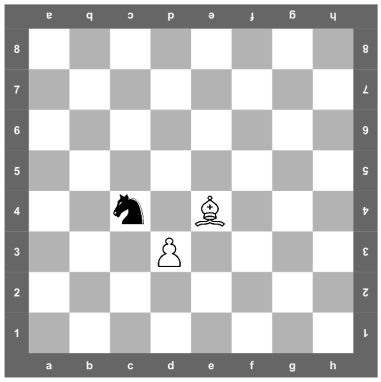

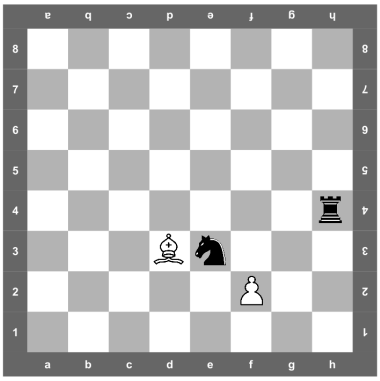

Indique d'une croix toutes les cases que peut atteindre le pion en 1 coup. /12

2.

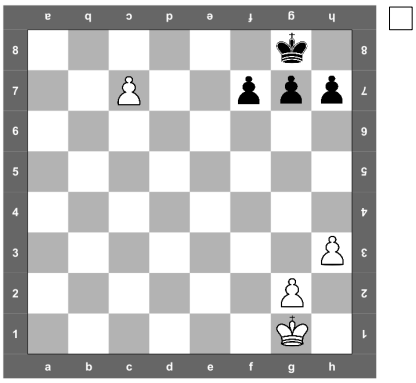

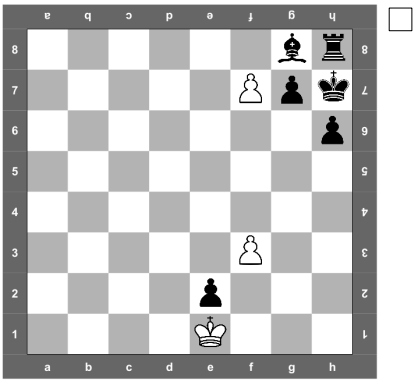

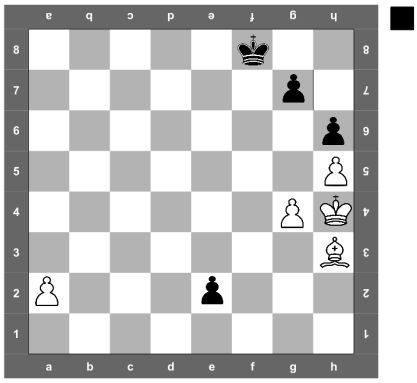

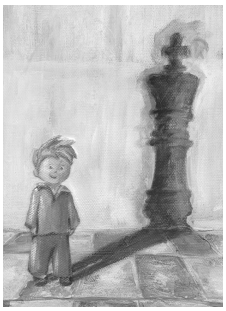

Dans ces 3 situations, le pion va à promotion. /9
Entoure la ou les pièce(s) de promotion qui matera ou materont l'adversaire.

Nom :

Prénom :

Classe :

Date :

37

 # - Échec et mat 8

/9

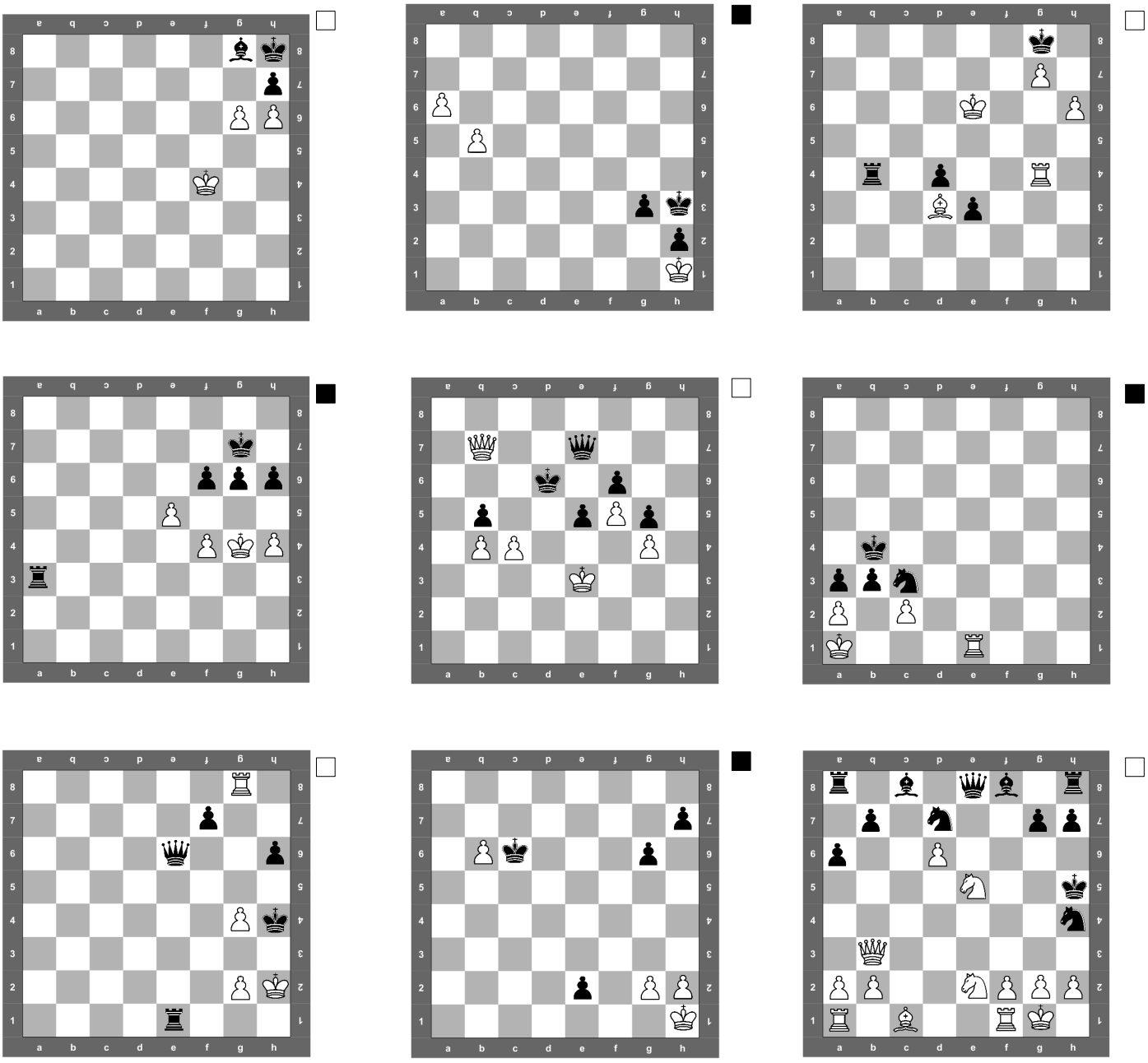

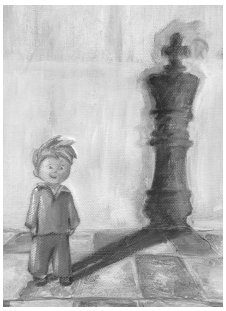

Mats en 1 coup
Trace à l'aide d'une flèche le mouvement du pion qui mate le Roi adverse.

Nom : 38

Prénom :

Classe :

Date :

- Échec et mat 9

/9

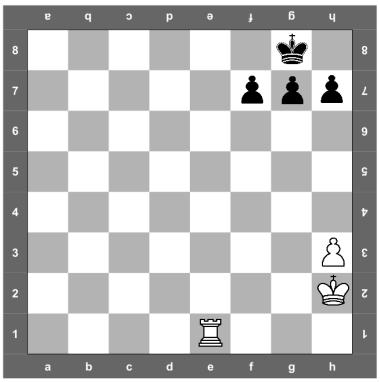

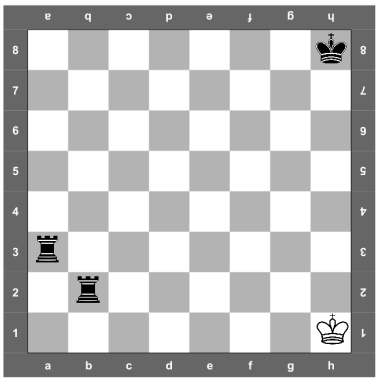

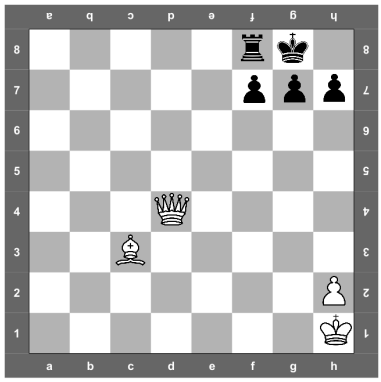

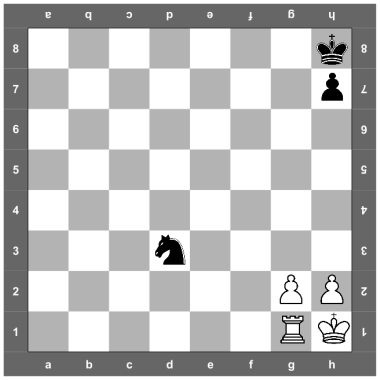

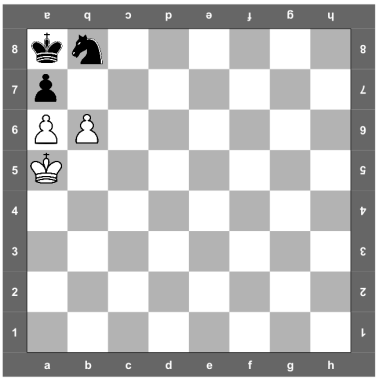

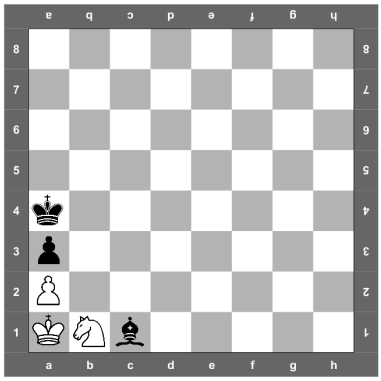

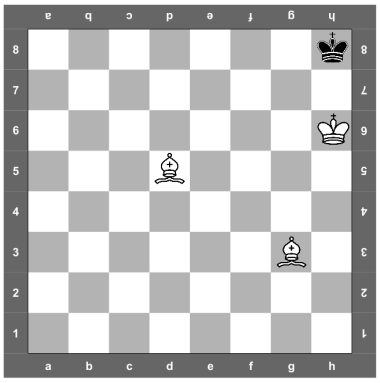

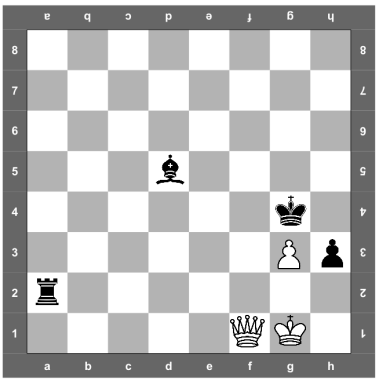

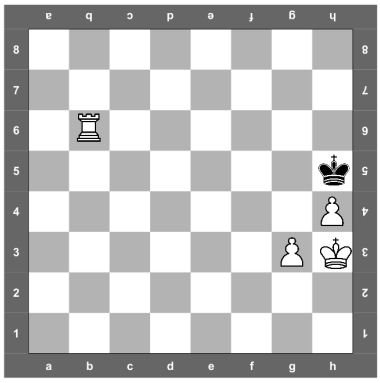

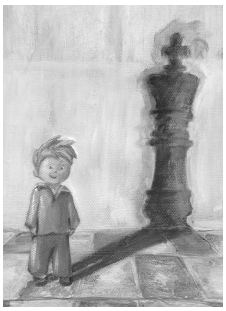

Mats en 1 coup
Trace à l'aide d'une flèche le mouvement de la pièce qui mate le Roi adverse.

Nom :

Prénom :

Classe :

Date :

41

Le roque 0-0 / 0-0-0

/9

Peut-on faire le petit roque ? /3

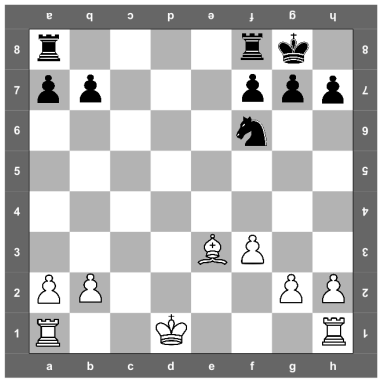

❒ Oui ❒ Non

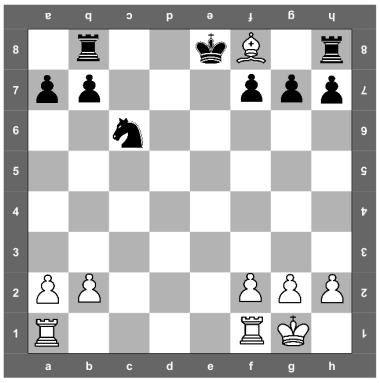

❒ Oui ❒ Non

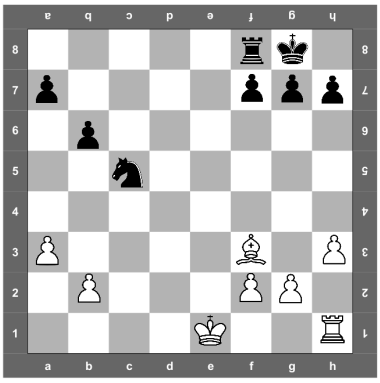

❒ Oui ❒ Non

Peut-on faire le grand roque ? /3

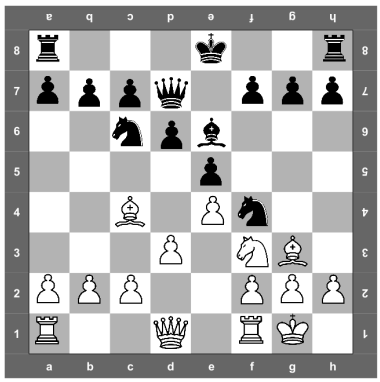

❒ Oui ❒ Non

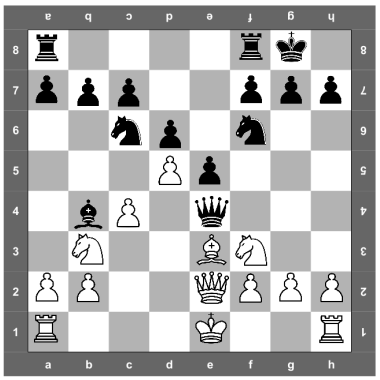

❒ Oui ❒ Non

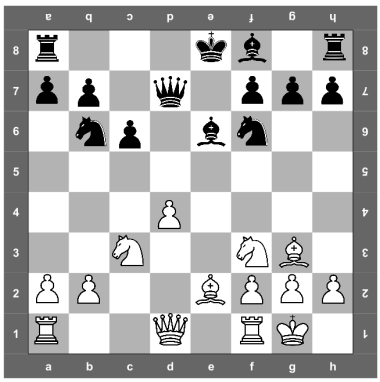

❒ Oui ❒ Non

Peut-on faire le roque ? /3

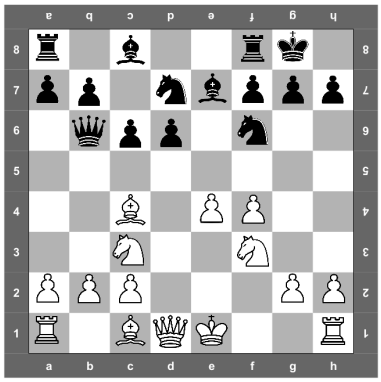

❒ Oui ❒ Non

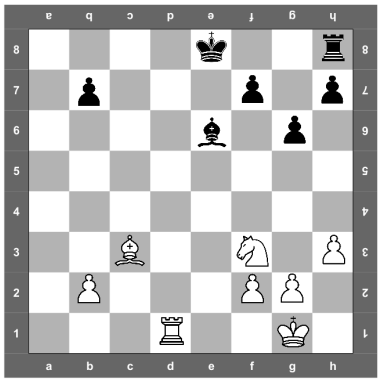

❒ Oui ❒ Non

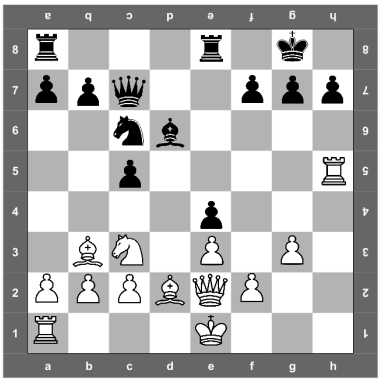

❒ Oui ❒ Non

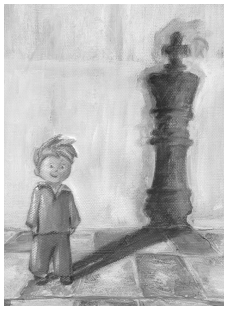

Nom :

45

Prénom :

Classe :

Date :

La notation

/9

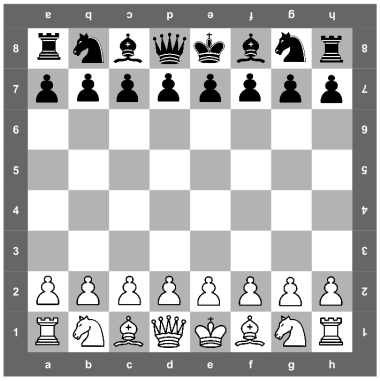

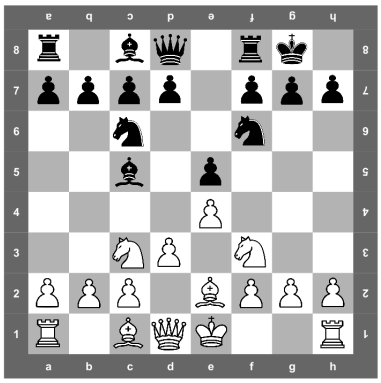

Voici la position après :

1. e4 e5
2. Cf3 Cc6
3. Cc3 Cf6
4. d3 Ff5
5. Fe2 0-0

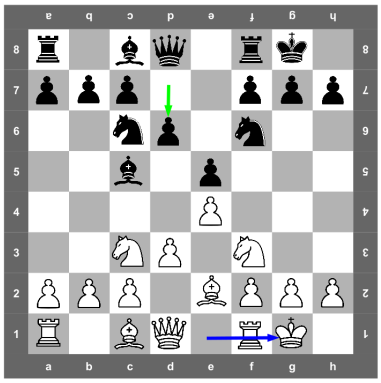

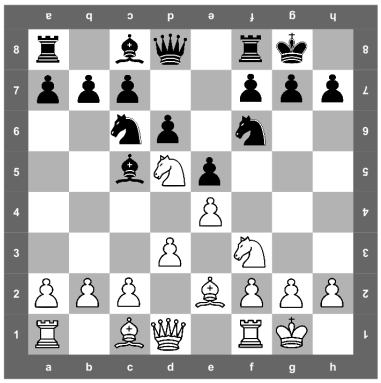

Note le 6e coup :

6. ……. …….

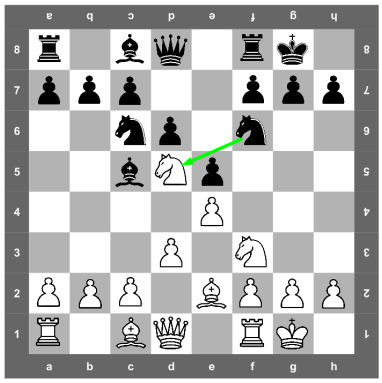

Les Blancs jouent :

7. Cd5 …….

Note le coup des Noirs :

7. Cd5 …….

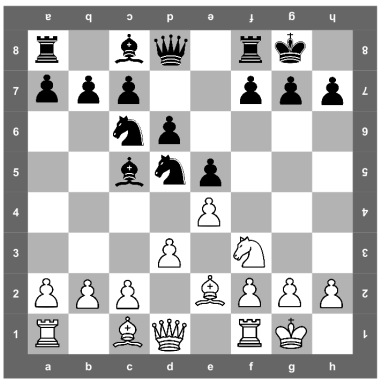

A présent, les Blancs vont jouer le 8e coup.

Ils prennent un Cavalier Noir.

1.

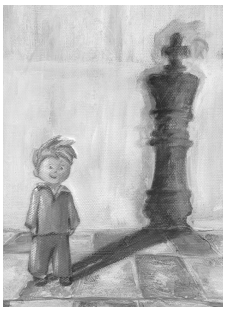

Trace le coup sur l'échiquier à l'aide d'une flèche.

2. Note le coup des Blancs :

8. ……. …….

Nom :

Prénom :

Classe :

Date :

49

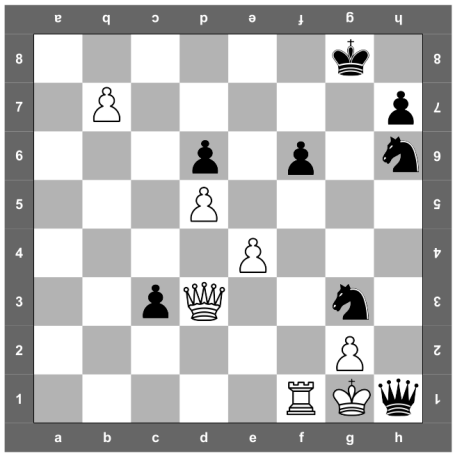

Jouer, c'est décider

□

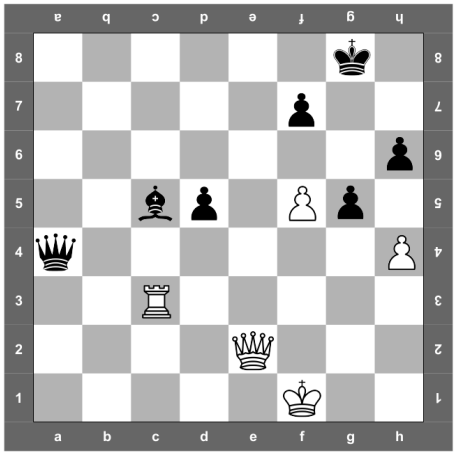

■

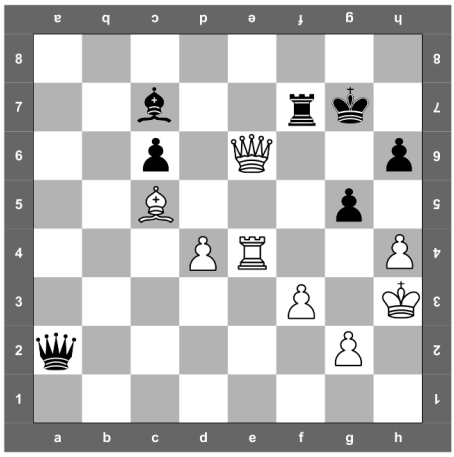

■

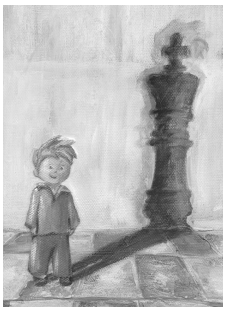

Nom : 50

Prénom :

Classe :

Date :

 # - Échec et mat 10

/9

Mats en 1 coup

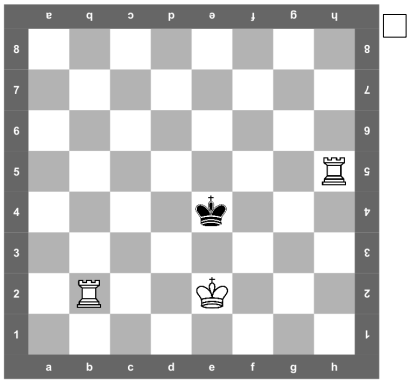

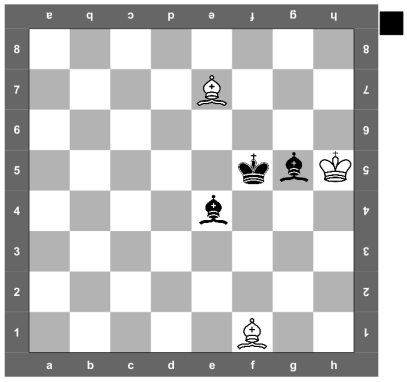

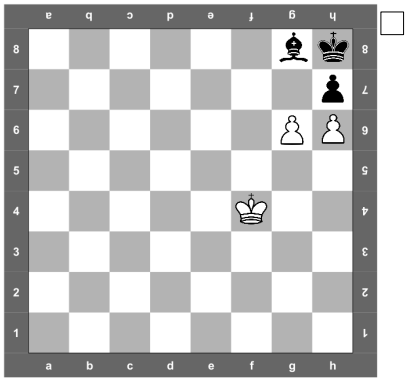

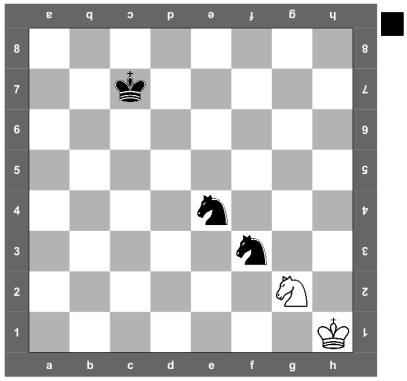

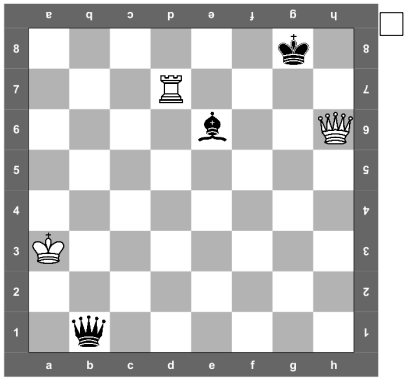

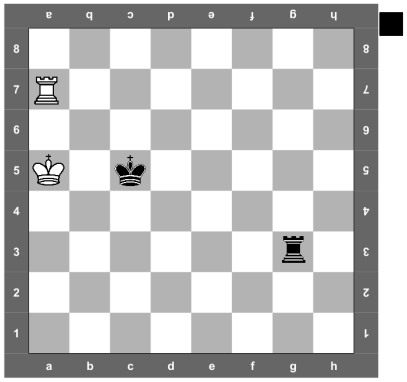

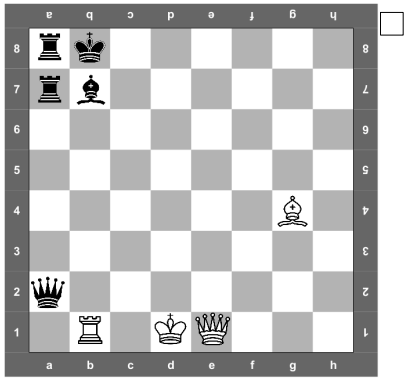

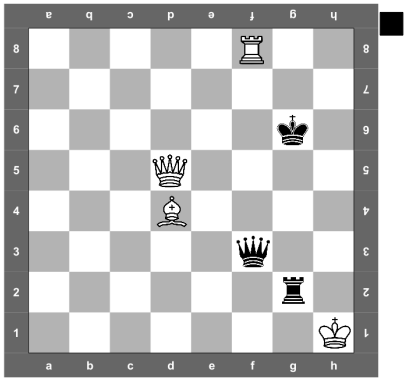

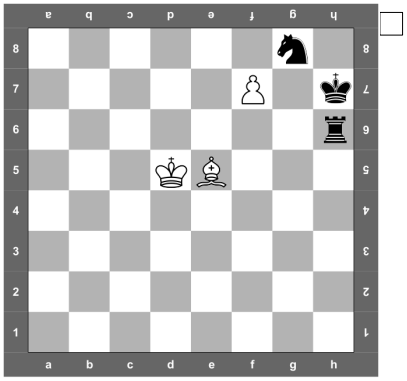

Trace à l'aide d'une flèche le mouvement de la pièce qui mate le Roi adverse.